Paper 3 Preparation Paper

AQA Foundation

Corbettmaths

You will need a calculator

Ensure you have: Pencil, pen, ruler, protractor, pair of compasses and eraser

Guidance

1. Read each question carefully before you begin answering it.
2. Don't spend too long on one question.
3. Attempt every question.
4. Check your answers seem right.
5. Always show your workings

Revision for this test

www.corbettmaths.com/contents

© CORBETTMATHS 2018

1.

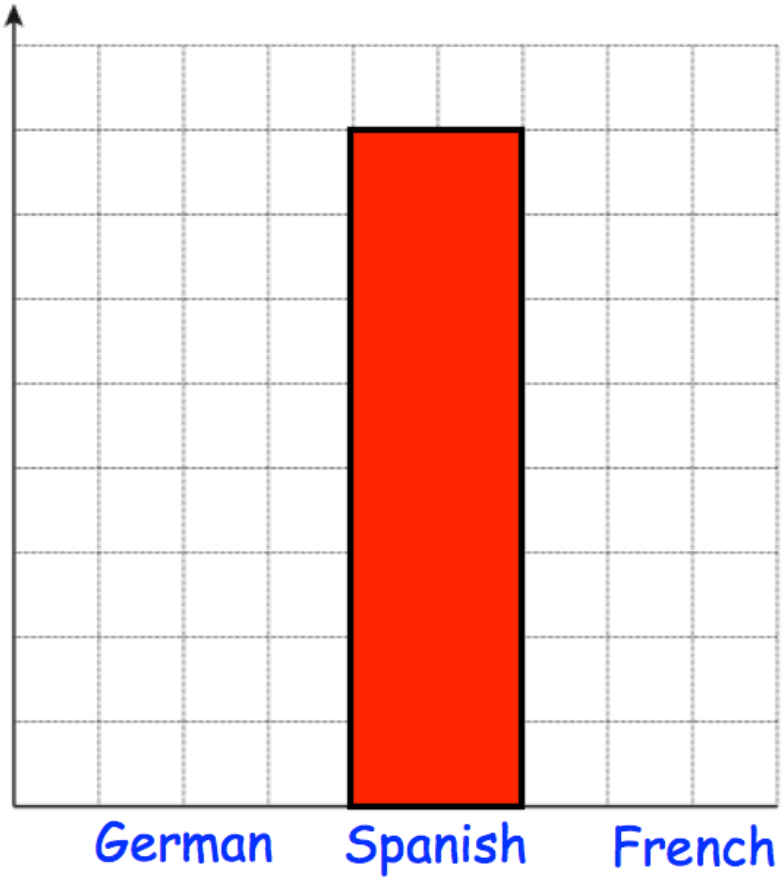

BAR CHARTS (video 147, 148)

Miss Jackson asked the 32 students in her tutor group which language they study.

Each student studies one language only.

Half of the students in the tutor group study Spanish.
Six more students study German than French.

Complete the bar chart.

(4)

© CORBETTMATHS 2018

2.

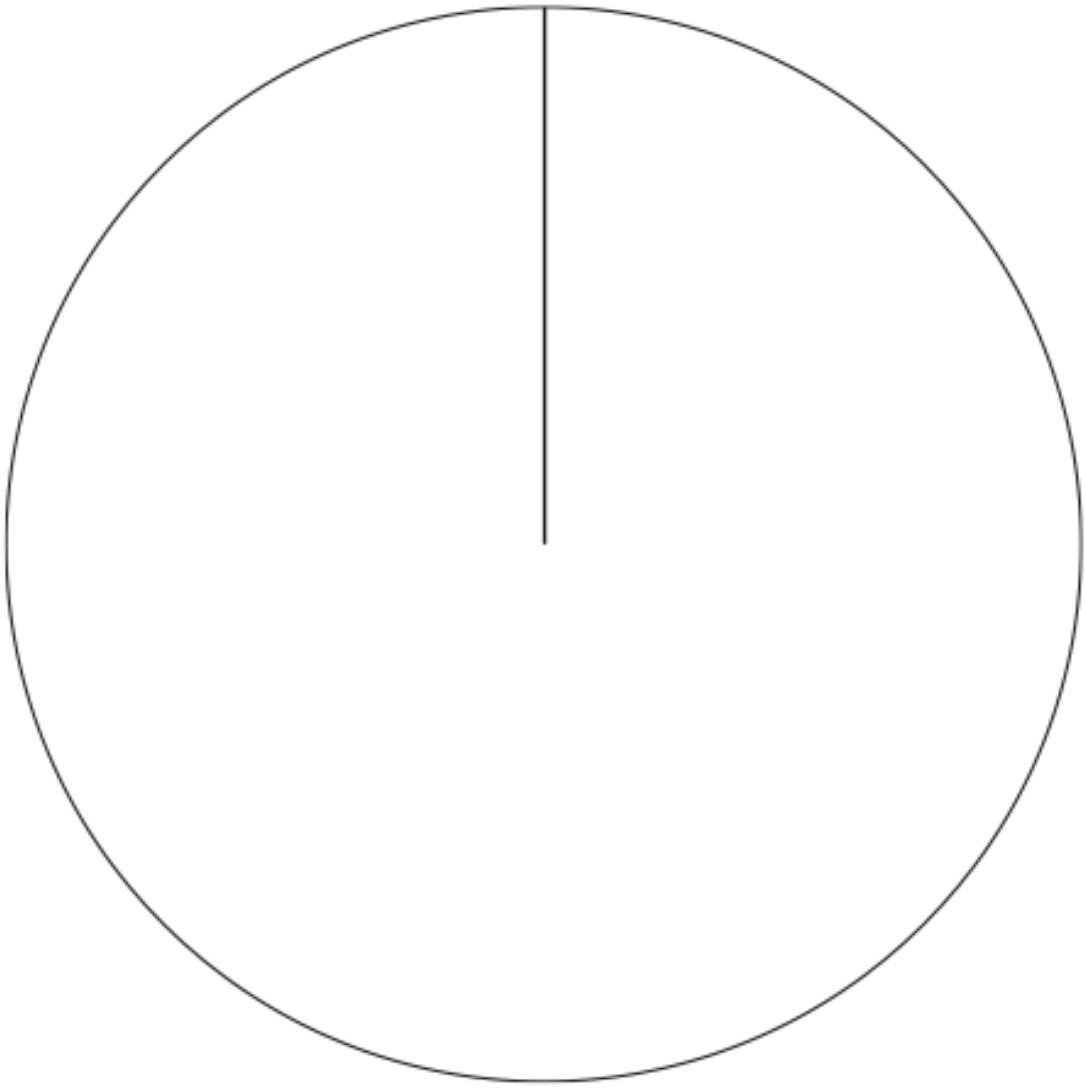

PIE CHARTS (video 163, 164)

The table gives information about the meals ordered on a Sunday.

Meal	Frequency
Chicken	14
Beef	9
Pork	57
Vegetarian	10

Draw an accurate pie chart to show this information.

(4)

© CORBETTMATHS 2018

3.

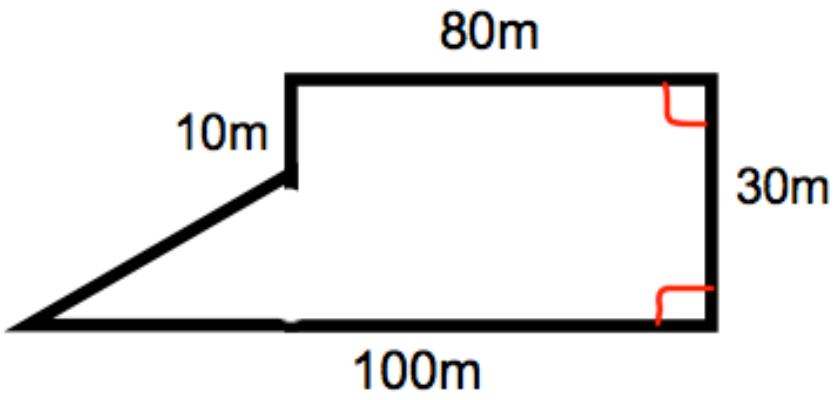

AREA OF A TRIANGLE (video 49)

The diagram below shows a farmer's field.

The farmer wants to plant a new crop.
Each sack of seed covers 30m².
The cost of each sack is £6.

Work out the cost to buy enough seed to cover the field.

£.....

(5)

© CORBETTMATHS 2018

4.

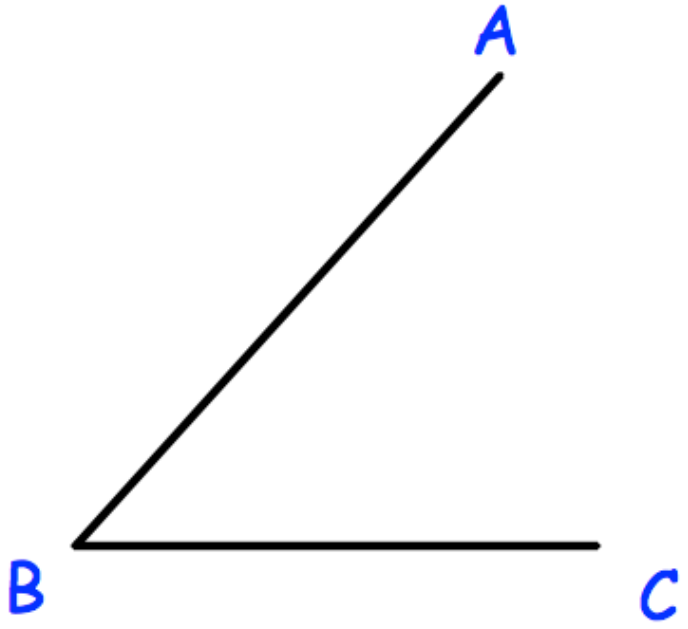

CONSTRUCTIONS (videos 72, 78, 83)

Using ruler and compasses, construct the bisector of angle ABC.

(2)

5.

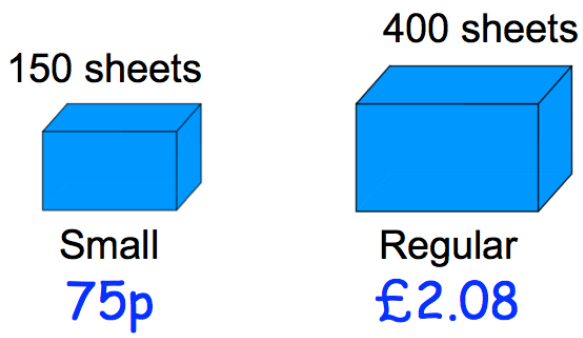

BEST BUYS (video 210)

There are two different packets of the same type of paper in a shop.

Which of the two packets gives the better value for money?
You must show your working.

(4)

© CORBETTMATHS 2018

6. FRACTIONS OF AMOUNTS (video 137)

When a bouncy ball is dropped it will rise to $\frac{4}{5}$ of the height it dropped from.

A ball is dropped from a height of 5 metres and is allowed to bounce repeatedly.

Which is the least number of bounces until its rebound height is less than 2 metres?

Show your working.

.....bounces
(3)

7. COMPOUND INTEREST (video 236)

A car was bought for £18000.
Its value depreciated by 15% each year for the first three years.

What was its value at the end of the three years?

£.....
(3)

© CORBETTMATHS 2018

8. ROUNDING (videos 276, 277a, 277b, 278)

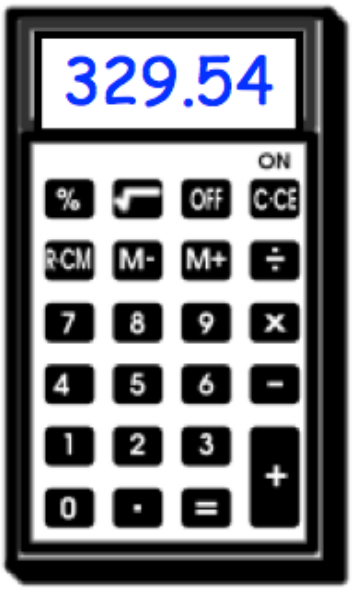

Holly works out the answer to 135.66 + 193.88 on a calculator.

Her answer is shown on the calculator.

(a) Round her answer to the nearest 10.

.....
(1)

(b) Round her answer to the nearest 100.

.....
(1)

(c) Round her answer to the nearest integer.

.....
(1)

(d) Round her answer to one decimal place.

.....
(1)

© CORBETTMATHS 2018

9. TWO-WAY TABLES (video 319)

100 people study one language at a college.

Some people study French.
Some people study Spanish.
The rest of the people study German.

54 of the people are male.
20 of the 29 people who study Spanish are female.
31 people study German.
15 females study French.

Work out the number of males who study German.

.....
(4)

© CORBETTMATHS 2018

10. PRIME NUMBERS (video 225)

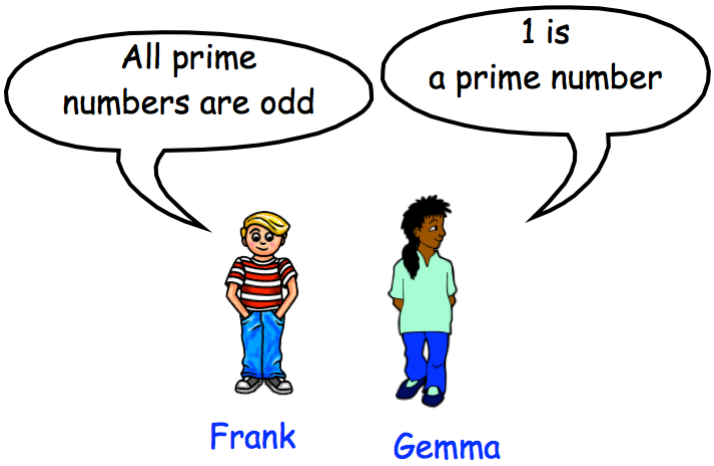

Give a reason why each child is wrong.

Frank: .....

.....

Gemma: .....

.....

(2)

© CORBETTMATHS 2018

11.

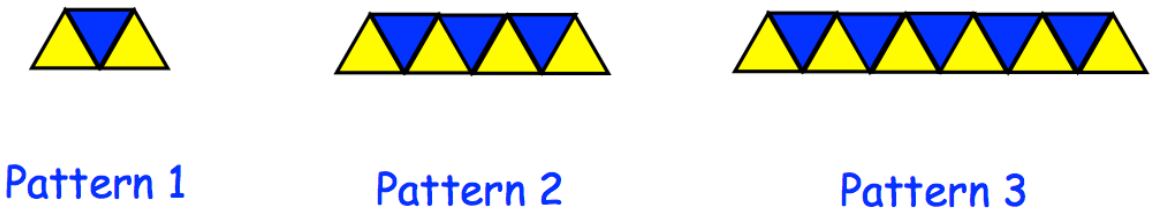

SEQUENCES (videos 286, 287, 290)

Patterns are made from yellow and blue triangles.

(a) How many yellow triangles are there in the n th pattern?

.....
(2)

(b) How many blue triangles are there in the n th pattern?

.....
(2)

(c) How many triangles, yellow and blue, are there in the 100th pattern?

.....
(2)

© CORBETTMATHS 2018

12. LCM/HCF (videos 223, 224)

(a) Write 60 as a product of its prime factors.

.....
(2)

(b) Find the Lowest Common Multiple (LCM) of 60 and 75.

.....
(2)

13. FACTORISING (video 117)

Factorise $2w^2 + w$

.....
(1)

14. FACTORISING QUADRATICS (video 118, 120)

Factorise $x^2 - x - 30$

.....
(2)

© CORBETTMATHS 2018

15. ESTIMATED MEAN (video 55)

Height	Frequency
$120 < h \leq 130$	51
$130 < h \leq 140$	120
$140 < h \leq 150$	66
$150 < h \leq 160$	59
$160 < h \leq 170$	4

Work out an estimate of the mean height

.....

(3)

© CORBETTMATHS 2018

16.

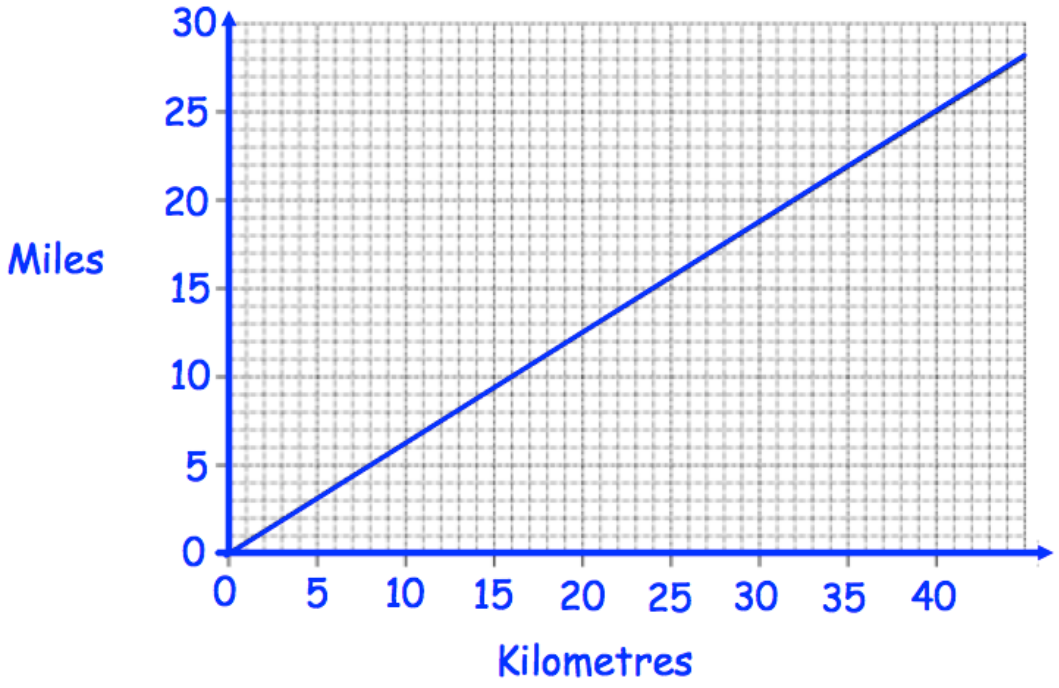

CONVERSION GRAPHS (video 151)

A conversion graph for kilometres and miles is shown.

(a) Use the graph to convert 40 kilometres to miles.

.....miles
(1)

(b) Use the graph to convert 10 miles to kilometres.

.....kilometres
(1)

(c) Convert 200 kilometres to miles.

.....miles
(2)

© CORBETTMATHS 2018

17. Express *v* in terms of *t*

$$t = \frac{v}{4} + 1$$

v = ...

(2)

18.

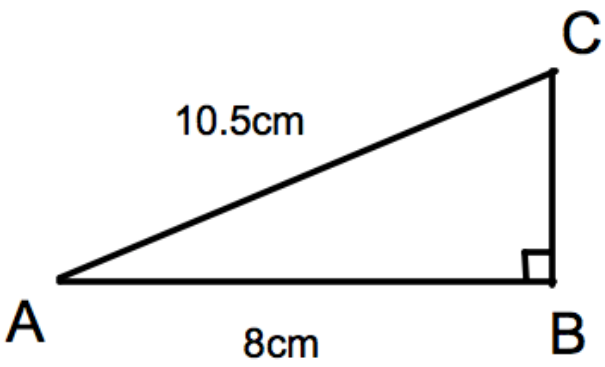

TRIGONOMETRY (video 329, 330, 331)

ABC is a right-angled triangle.

Calculate the size of angle ACB.

.....^{0}

(3)

© CORBETTMATHS 2018

19. VENN DIAGRAMS (video 380)

There are 80 students in year 11.

9 students study French and German.
35 students only study French
2 students do not study French or German.

(a)

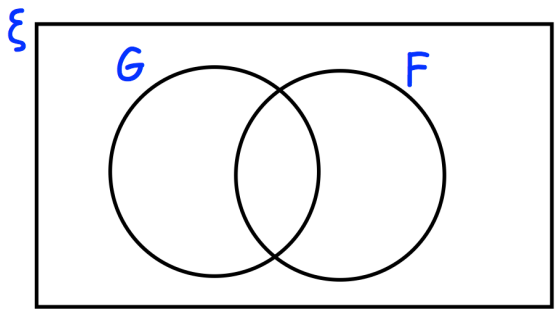

Complete the Venn diagram

(2)

(b) Work out how many students study only German.

.....

(1)

20.

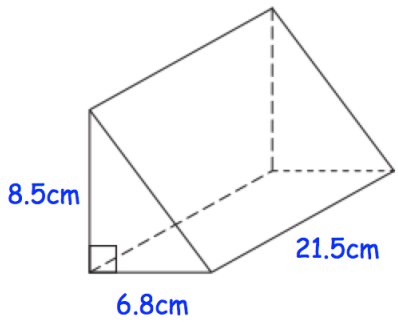

VOLUME OF A PRISM (video 356)

Shown below is a triangular prism.

Find the volume of the triangular prism.

.....cm^3

(3)

© CORBETTMATHS 2018

21. ANGLES IN PARALLEL LINES (video 25)

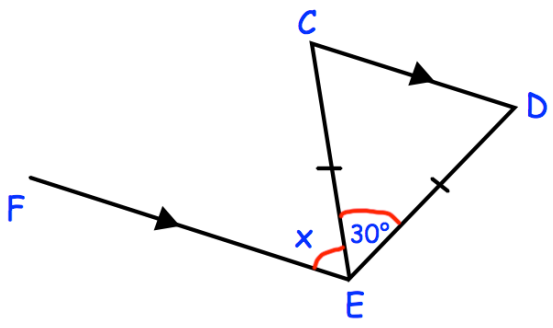

Triangle CDE is isosceles.
CD is parallel to FE.
Angle CED = 30°

Work out the size of angle x.

.....°
(3)

22. SIMULTANEOUS EQUATIONS (Videos 295, 298)

Solve the simultaneous equations

$4x + 3y = 5$
$2x - 5y = 9$

Do not use trial and improvement

x = ... y = ...
(4)

© CORBETTMATHS 2018

23. REVERSE PERCENTAGES (Video 240)

A fish tank sprung a leak and loses 45% of its water.
There is now 363 litres of water in the fish tank.

How much water was in the fish tank before the leak?

.....l
(3)

24. NTH TERM - LINEAR (video 288, 289)

The first 5 terms in a number sequence are

2 2.5 3 3.5 4 ... ...

(a) Work out the *n*th term of the sequence.

.....
(2)

(b) Work out the 20th term of the sequence.

.....
(2)

© CORBETTMATHS 2018

25.

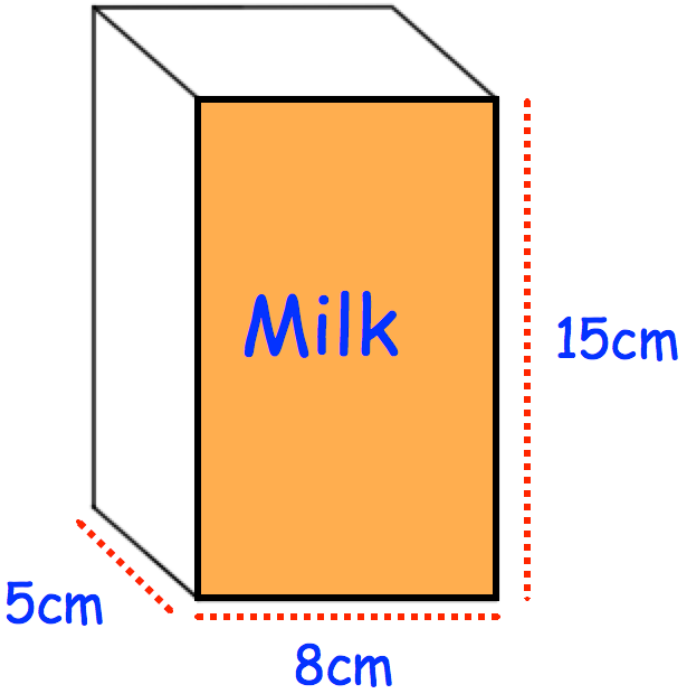

VOLUME OF A CUBOID (video 355)

A carton of milk is shown below.
The carton is in the shape of a cuboid.

The depth of the milk in the carton is 12cm.

The carton is turned so that it stands on the shaded (orange) face.

Work out the depth of the milk now.

.....cm
(3)

© CORBETTMATHS 2018

26. SPEED (video 299)

A helicopter flies 240 miles in 2 hours 30 minutes.

Calculate the average speed, in mph, of the helicopter.

.....mph
(2)

27.

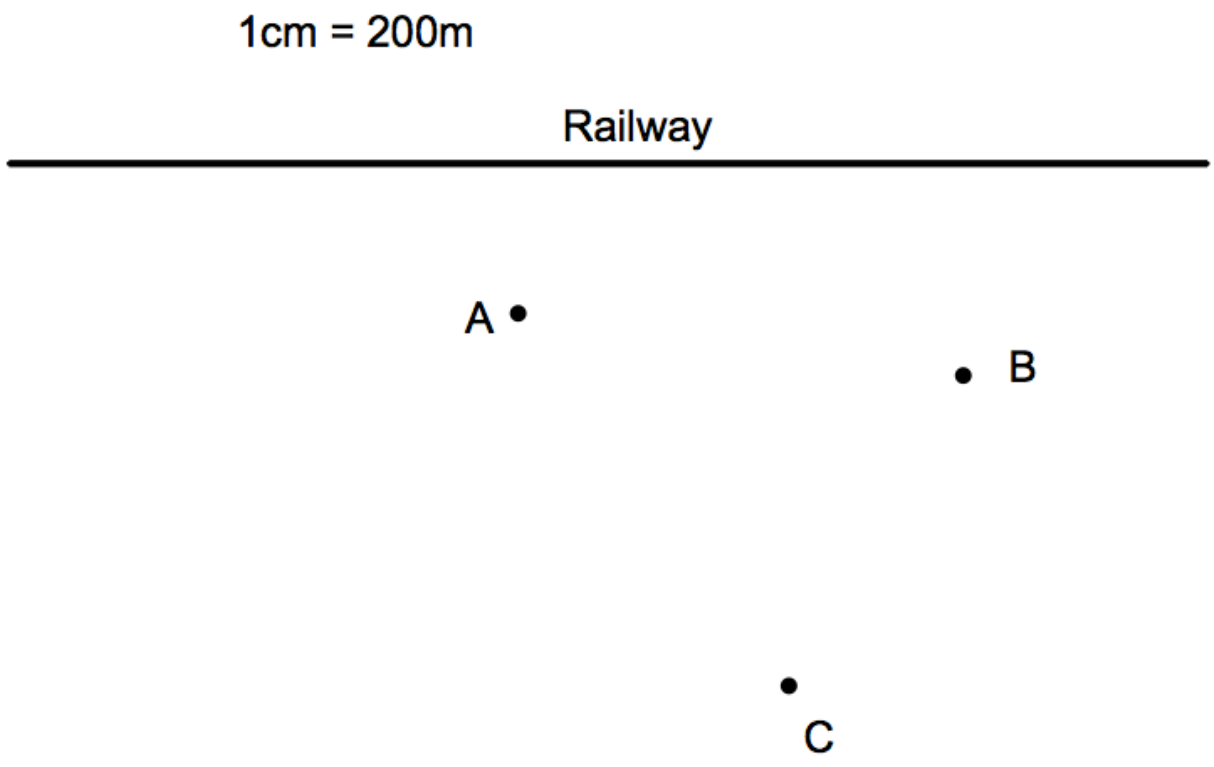

LOCI (videos 75, 76, 77)

A phone box is located near three houses, A, B and C.

The phone box is less than 500m from the railway track.
The phone box is between 300m and 500m from house A.
The phone box is closer to house C than house B.

Shade the region on the map where the phone box could is located.

(5)

© CORBETTMATHS 2018

28. DENSITY (video 384)

Iron has a density of 7.8g/cm³.
A solid iron statue has a mass of 487.5g.
Work out the volume of the statue.

……..cm³
(2)

29.

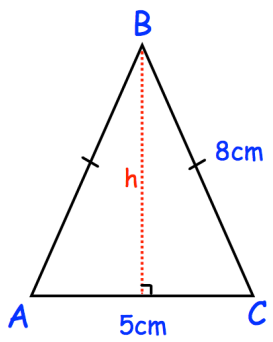

PYTHAGORAS (Video 257)

ABC is an isosceles triangle.
AB = BC = 8cm
AC = 5cm

Calculate the height of the triangle.

.....cm
(3)

© CORBETTMATHS 2018

30. VECTORS (Video 353a)

Given $a = \begin{pmatrix} 6 \\ -4 \end{pmatrix}$ $b = \begin{pmatrix} -2 \\ 1 \end{pmatrix}$

Work out $2\mathbf{a} + \mathbf{b}$

.....

(3)

© CORBETTMATHS 2018