Paper 2 and Paper 3 Preparation Paper

AQA - Foundation

High Chance

Corbettmaths

Ensure you have: Pencil, pen, ruler, protractor, pair of compasses and eraser

You will need a calculator

Guidance

1. Read each question carefully before you begin answering it.
2. Don't spend too long on one question.
3. Attempt every question.
4. Check your answers seem right.
5. Always show your workings

Revision for this test

www.corbettmaths.com/contents

© CORBETTMATHS 2018

Question	Topic	Video number
1	Place Value	222
2	Ordering Decimals	95
3	Negative Numbers	205 to 209
4	Function Machines	386
5	Cube Numbers and Cube Roots	212, 214
6	Recipes	256
7	Coordinates	84
8	Faces, Edges, Vertices	5, 3
9	Timetables	320
10	Distance Charts	318
11	Translations	325, 326
12	Parts of the Circle	61
13	Nets	4
14	Listing Outcomes	253
15	Estimation	215
16	Square numbers and Square roots	226, 228
17	Product of primes	223
18	Ratio	269, 270, 271
19	Units	347, 349
20	Estimated Mean	55
21	Ratio	269, 270, 271
22	Negative Indices	175
23	Cubic Graphs	344
24	Reciprocal Graph	346
25	Surface Area	310
26	Density	384
27	Pressure	385
28	Enlargements	104, 105, 107
29	Arc Length	58
30	Area of a Sector	46

© CORBETTMATHS 2018

Question	Topic	Video number
31	Surface area of Solids	313, 314
32	Volume of Spheres/Cones	359, 361
33	Vectors (Columns)	353a
34	Congruent Triangles	67
35	Similar Shapes	292
36	Quadratic Graphs	264
37	Indices	172, 174
38	Area of a Trapezium	48

1. Here are four digits.

9 4 7 5

(a) Use two of these digits to make the largest possible two-digit number.

.....
(1)

(b) Use all four of these digits to make the four-digit number closest to 5000.

.....
(1)

---

2. Write these numbers in order of size.
Start with the smallest number.

4.2 0.42 0.024 0.93 0.039

.....
(1)

© CORBETTMATHS 2018

3. (a) Work out the difference between –3°C and 4°C

.....°C
(1)

At 5am the temperature is –6°C
By 2pm the temperature went up by 9°C
From 2pm to 11pm the temperature went down by 15°C

(b) Work out the temperature at 11pm

.....°C
(2)

4.

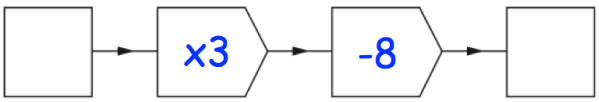

(a) Work out the output, when the input is 10.

.....
(1)

(b) Work out the input, when the output is 13.

.....
(1)

(c) If the input is the same as the output, work out the input.

.....
(1)

© CORBETTMATHS 2018

5. From the list of numbers

3 6 8 14 16 28 41 64

(a) write down the cube numbers

..... and .....
(2)

(b) write down the cube root of 27.

.....
(1)

---

6. Thomas has a recipe for making Rice Krispie cakes.
The recipe uses 120g of chocolate and 80g of Rice Krispies to make 12 cakes.

(a) How much chocolate should Thomas use to make 30 cakes?

.....g
(2)

(b) What is 120g out of 200g expressed as a percentage?

.....%
(1)

© CORBETTMATHS 2018

7.

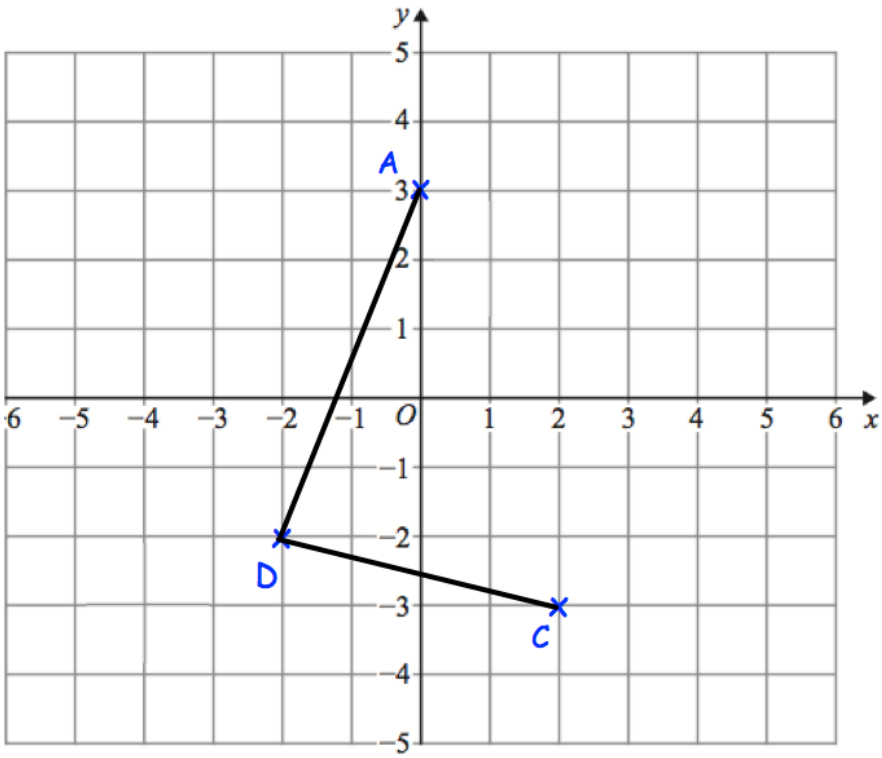

The points A (0, 3), C (2, -3) and D (-2, -2) are shown.

ABCD is a parallelogram.
Complete the parallelogram and write down the coordinates of B.

(..... , ...)
(2)

8.

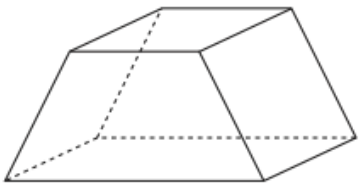

Below is a solid.

(a) Write down the number of faces

.....
(1)

(b) Write down the number of vertices

.....
(1)

© CORBETTMATHS 2018

9. Here is part of a timetable for a bus.

Southville	09 18	10 38	12 05
Leek	09 28	10 48	-------
Milton	09 41	11 01	-------
Newtown	09 49	11 09	-------
Red Island	09 55	11 15	12 36
Sandville	10 13	11 33	-------
Bakerstown	10 31	11 51	13 00

A bus leaves Southville at 10 38

(a) At what time should the bus arrive at Newtown?

.....
(1)

(b) How long will the journey take?

.....minutes
(1)

James arrives at the Milton bus stop at 09 29.
He waits for the next bus to Red Island.

(c) (i) How many minutes should he wait?

.....minutes
(1)

(ii) At what time should James arrive at Red Island?

.....
(1)

Sally wants to travel from Southville to Bakerstown.
The 12 05 is an 'express' bus.

(d) How many minutes shorter is the journey if she takes the 'express bus?'

.....minutes
(2)

© CORBETTMATHS 2018

10.

Bilton				
23	Newtown			
28	30	Portsville		
23	11	32	Leek	
55	42	67	14	Castletown

The table above shows the distance in miles between some cities.

(a) Write down the distance between Bilton and Leek.

..... miles
(1)

James drives from Newtown to Castletown.
He then drives from Castletown to Bilton.
He then drives from Bilton to Leek.

(b) Work out the total distance travelled.

..... miles
(2)

© CORBETTMATHS 2018

11.

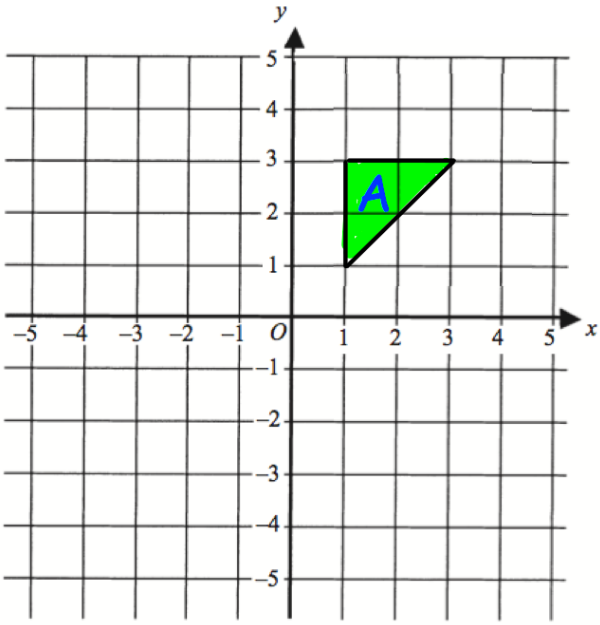

Translate triangle A by the vector $\begin{pmatrix} -3 \\ 1 \end{pmatrix}$

(2)

12.

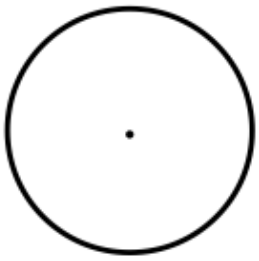

(a) Draw a radius on the circle.

(1)

(b)

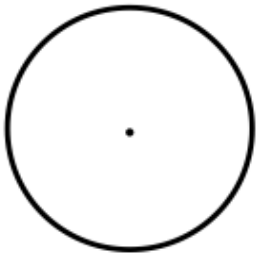

Draw an arc on the circle.

(1)

© CORBETTMATHS 2018

13.

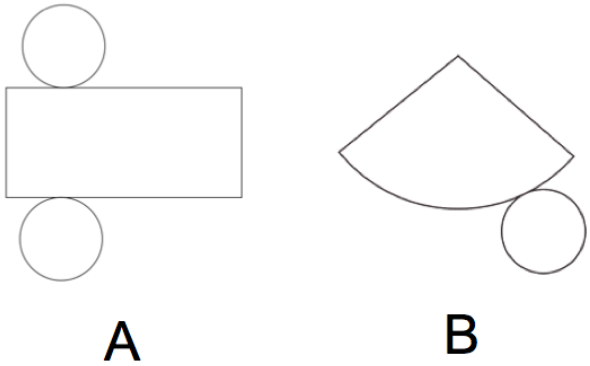

Below are the nets of two solid shapes.

(a) Write down the shape that is made from Net A.

.....

(1)

(b) Write down the shape that is made from Net B.

.....

(1)

---

14. William is going to attend a two day summer camp at his local leisure centre. He can take part in one activity on Monday and one activity on Tuesday.

Monday	Tuesday
Golf	Ice-skating
Football	Swimming
Rugby	Dodgeball
Hockey	Basketball

List all the possible combinations of activity he can take part in.

.....

.....

(2)

© CORBETTMATHS 2018

15. In a theatre there are 29 rows and in each row there are 32 seats.
Each ticket costs £19.75

Work out an estimate for the total income from ticket sales.

£.....

(3)

---

16. Megan says “when you square root a number, the answer is always smaller.”

Show she is wrong.

(2)

© CORBETTMATHS 2018

17. (a) Write 50 as a product of its prime factors.

.....

(2)

(b) Find the Lowest Common Multiple (LCM) of 32 and 50.

.....

(2)

---

18. The angles in a triangle are in the ratio 1 : 2 : 9

What is the size of the largest angle?

.....

(2)

© CORBETTMATHS 2018

19. The weight of a 2p coin is 7g.

Find the weight of £6 worth of 2p coins.
Give your answer in kilograms.

.....kilograms
(4)

---

20. Timothy asked 30 people how long it takes them to get to school.

The table shows some information about his results.

Time (t minutes)	Frequency
$0 < t \leq 10$	2
$10 < t \leq 20$	8
$20 < t \leq 30$	12
$30 < t \leq 40$	7
$40 < t \leq 50$	1

Work out an estimate for the mean time taken.

.....minutes
(4)

© CORBETTMATHS 2018

21. Chris and Molly win money in a competition.
They share the money in the ratio 2 : 3
Molly receives £240.

(a) How much money does Chris receive?

£.....
(2)

(b) How much money did they win in the competition?

£.....
(1)

---

22. Work out

$$10^{-2}$$

Give your answer as a decimal.

.....
(2)

© CORBETTMATHS 2018

23. (a) Complete the table of values for $y = x^3 - 2x + 3$

x	-2	-1	0	1	2
y					

(2)

(b)

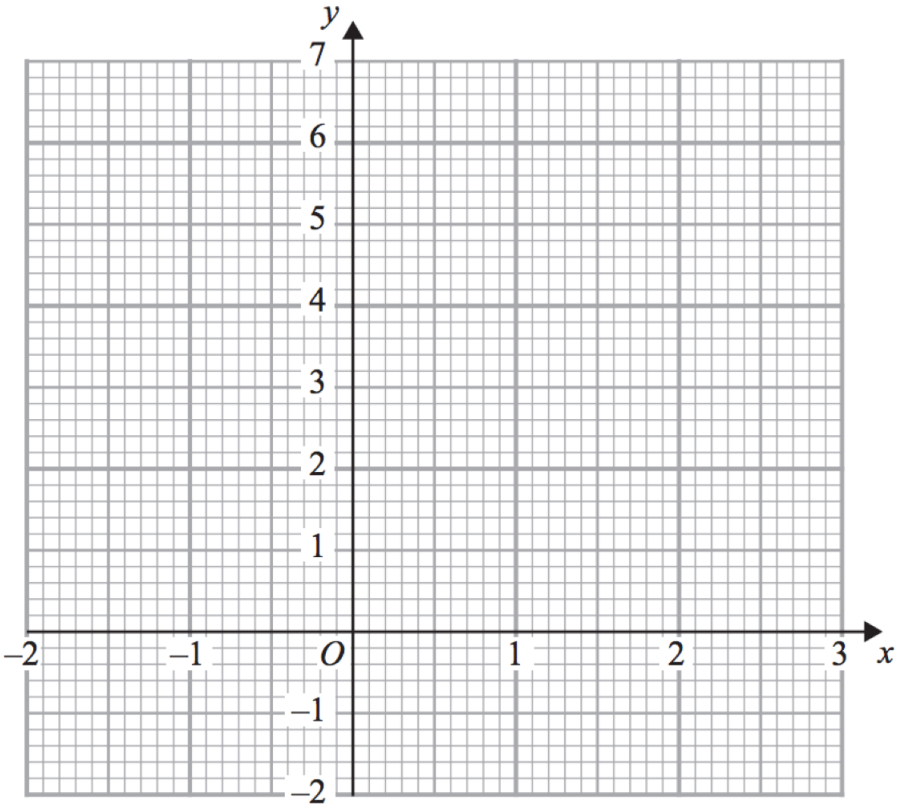

On the grid, draw the graph of $y = x^3 - 2x + 3$ for the values of x
$-2 \leq x \leq 2$

(2)

© CORBETTMATHS 2018

24. (a) Complete the table of value for $y = \frac{4}{x}$

x	0.5	1	2	4	8	10
y						

(2)

(b)

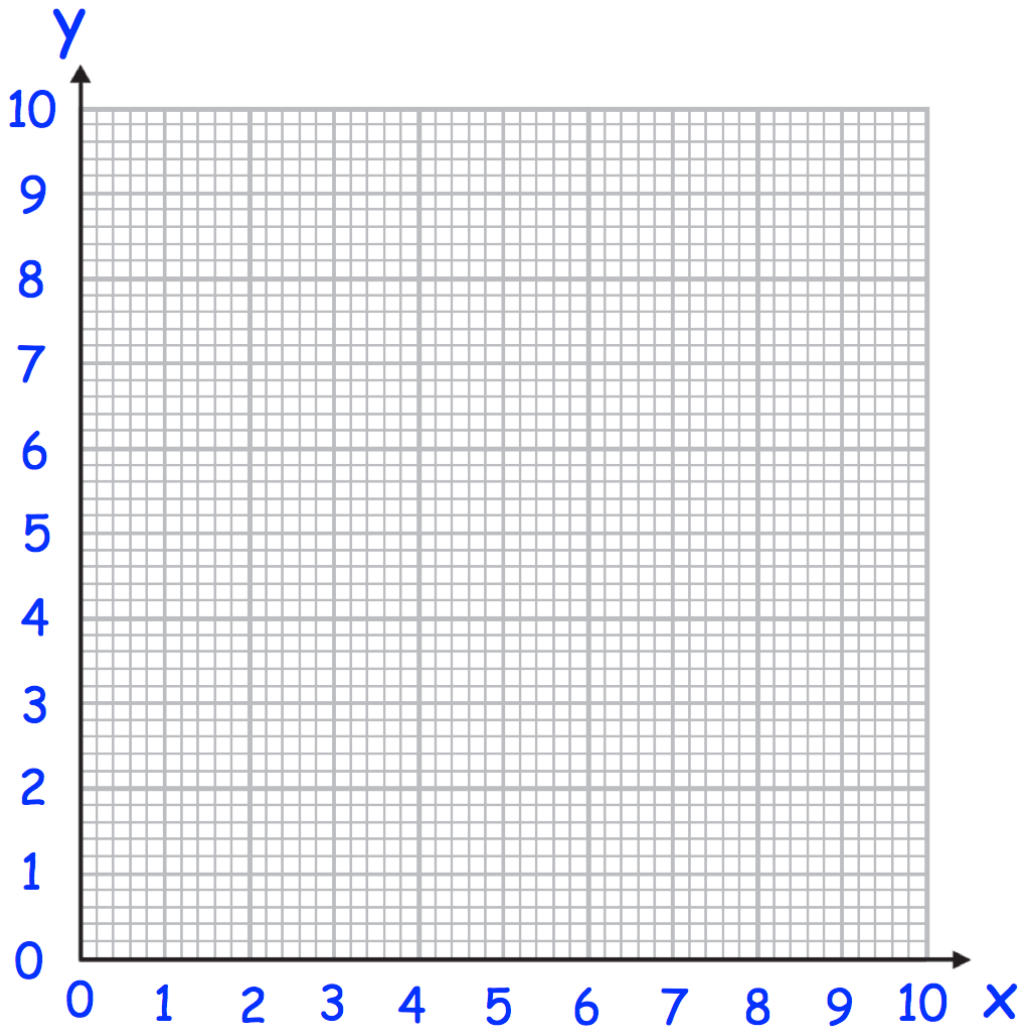

On the grid, draw the graph of $y = \frac{4}{x}$ for $0.25 \leq x \leq 10$

(2)

© CORBETTMATHS 2018

25.

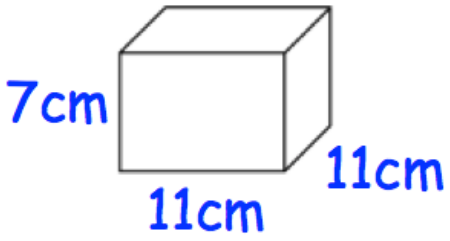

Work out the surface area of this cuboid.
State the units of your answer.

.....
(3)

26. Iron has a density of 7.8g/cm³.
A solid iron statue has a mass of 877.5g.
Work out the volume of the statue.

……..cm³
(2)

© CORBETTMATHS 2018

27.

A box is placed on the floor.

The area of the box in contact with the floor is $2.4m^2$
Pressure exerted on the floor 16 newtons/m^2

Work out the force exerted by the box on the floor.

.....N
(3)

© CORBETTMATHS 2018

28.

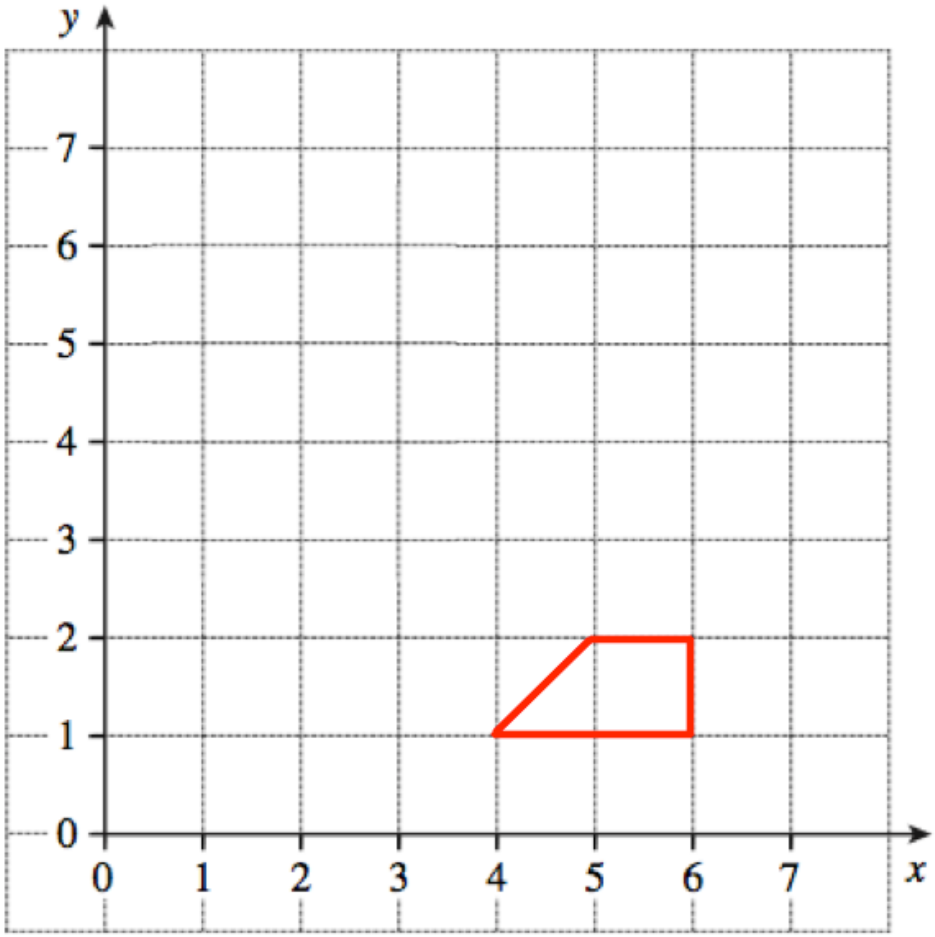

Enlarge the trapezium by scale factor 3, centre (6, 0).

(2)

© CORBETTMATHS 2018

29.

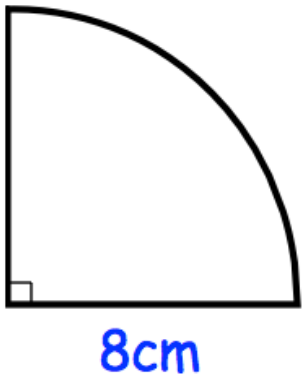

Calculate the perimeter of the sector.

.....cm
(2)

30.

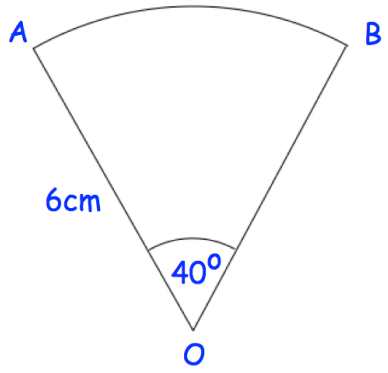

OAB is a sector of a circle.

Find the area of the sector.

.....cm²
(3)

© CORBETTMATHS 2018

31.

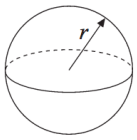

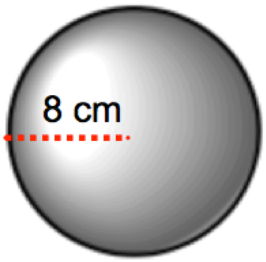

Shown is a sphere with radius 8cm.

Surface area of sphere $= 4\pi r^2$

Calculate the surface area of the sphere.
Give your answer to 1 decimal place.

.....cm²
(3)

32.

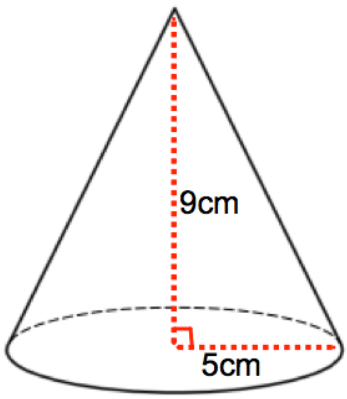

A cone has base radius 5cm and perpendicular height 9cm.

Volume of cone $= \frac{1}{3}\pi r^2 h$

Curved surface area of cone $= \pi r l$

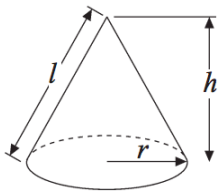

Work out the volume of the cone.

.....cm³
(3)

© CORBETTMATHS 2018

33. Given $a = \begin{pmatrix} 6 \\ -4 \end{pmatrix}$ $b = \begin{pmatrix} -2 \\ 1 \end{pmatrix}$

Work out $2\mathbf{a} + \mathbf{b}$

.....

(3)

34.

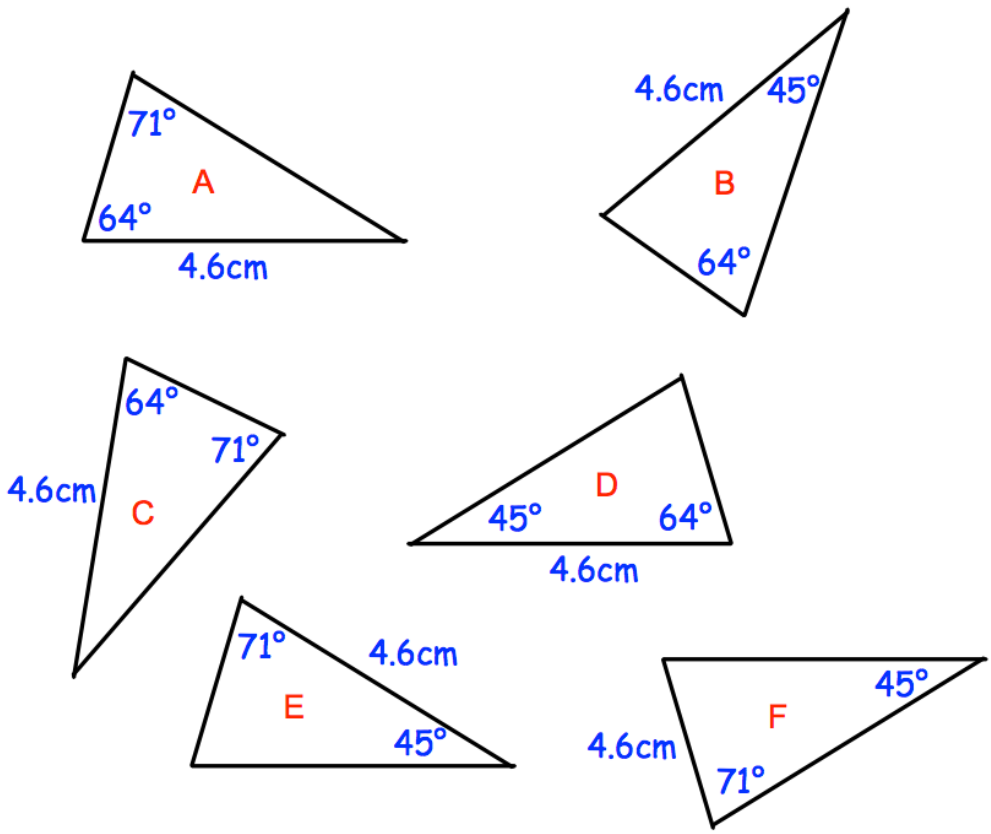

Shown below are six triangles that are not drawn accurately.

Which two triangles are congruent to triangle A?

..... and .....

(2)

© CORBETTMATHS 2018

35.

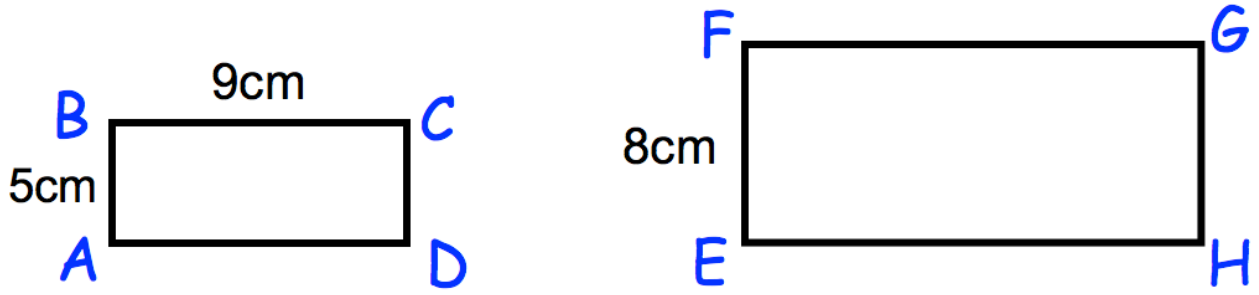

Not drawn accurately

Rectangles *ABCD* and *EFGH* are similar.

AB = 5cm
BC = 9cm
EF = 8cm

Work out the length of FG.

.....cm
(2)

© CORBETTMATHS 2018

36. (a) Complete the table of values for $y = x^2 - 3x$

x	–2	–1	0	1	2	3	4
y	10		0	-2		0	

(2)

(b)

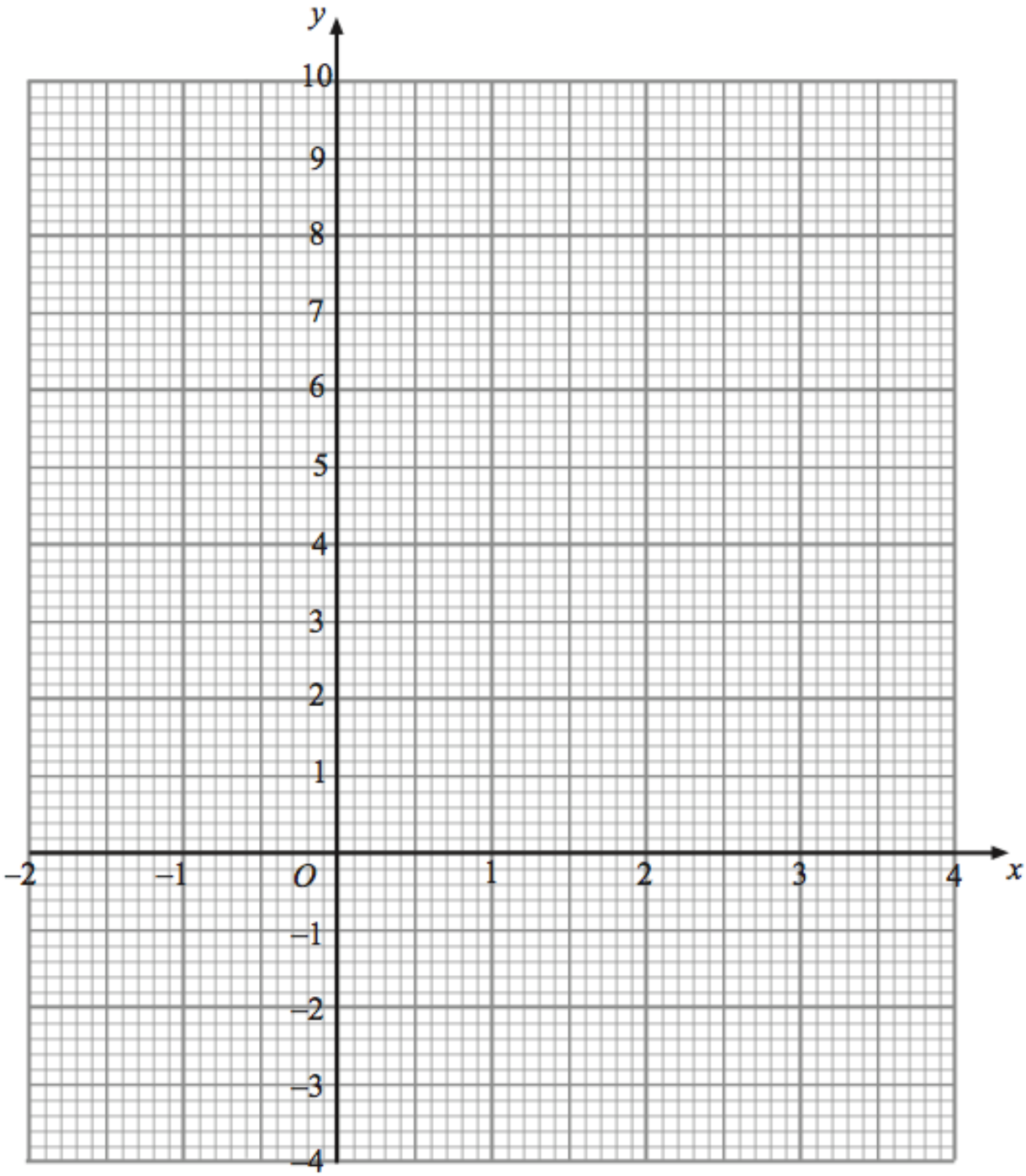

On the grid, draw the graph of $y = x^2 - 3x$ for the values of x from -2 to 4.

(2)

© CORBETTMATHS 2018

37. (a) Simplify

$$m^5 \times m^3$$

.....
(1)

(b) Simplify

$$m^8 \div m^2$$

.....
(1)

(c) Simplify

$$(m^3)^2$$

.....
(1)

38.

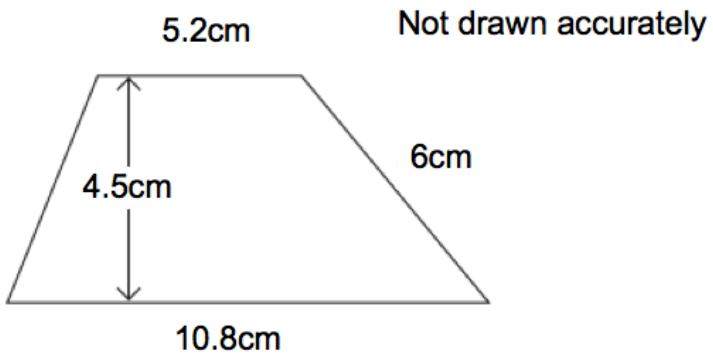

Calculate the area of the trapezium.

.....cm²
(2)

© CORBETTMATHS 2018