Name: SOLUTIONS

GCSE 9-1 Higher
Practice Paper
Set B
Paper 3 - Calculator

Corbettmaths

Equipment

1. A black ink ball-point pen.
2. A pencil.
3. An eraser.
4. A ruler.
5. A pair of compasses.
6. A protractor.
7. A calculator

Guidance

1. Read each question carefully.
2. Don't spend too long on one question.
3. Attempt every question.
4. Check your answers seem right.
5. Always show your workings

Information

1. Time: 1 hour 30 minutes
2. The maximum mark for this paper is 80.
3. You may use tracing paper.

Question	Mark	Available
1		4
2		4
3		3
4		2
5		3
6		2
7		2
8		4
9		2
10		3
11		3
12		5
13		3
14		5
15		5
16		7
17		6
18		5
19		2
20		5
21		5
Total		80

© CORBETTMATHS 2018

1. Sally is raising money for charity.
The table below has been given to her from the website.
The donation amounts are in pounds.

Donation	Frequency	m.p × f
$0 < d \leq 5$	44	2.5×44 = 110
$5 < d \leq 10$	35	7.5×35 = 262.5
$10 < d \leq 20$	16	15×16 = 240
$20 < d \leq 50$	3	35×3 = 105
$50 < d \leq 100$	2	75×2 = 150
total	100	867.5

(a) Calculate an estimate for the mean donation.

$$\frac{867.5}{100} = 8.675$$

£ 8.68

(3)

(b) What percentage of the donations are greater than £20?

5 out of 100 are > £20

5 %

(1)

© CORBETTMATHS 2018

2.

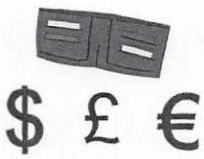

Nancy goes to the Post Office to exchange money.

Exchange Rates
£1 : $1.31
£1 : €1.14
*Commission Charged

Nancy changes $759.80 and €342 into pounds sterling.
The Post Office deducts their commission and gives Nancy £827.20

What is the percentage commission?

$759.80 ÷ 1.31 = £580
€342 ÷ 1.14 = £300
£880

so she's charged 880 - 827.20 = £52.80

$\frac{52.8}{880} = 6\%$

6 %
(4)

3.

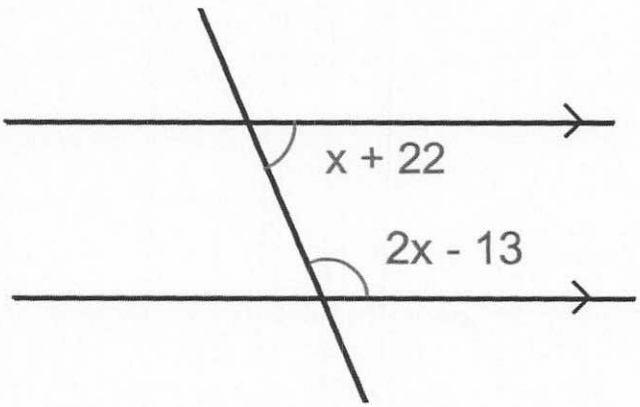

Find x

$x + 22 = 180 - (2x - 13)$

$x + 22 = 193 - 2x \Rightarrow 3x = 171$

$x = 57$ °
(3)

© CORBETTMATHS 2018

4.

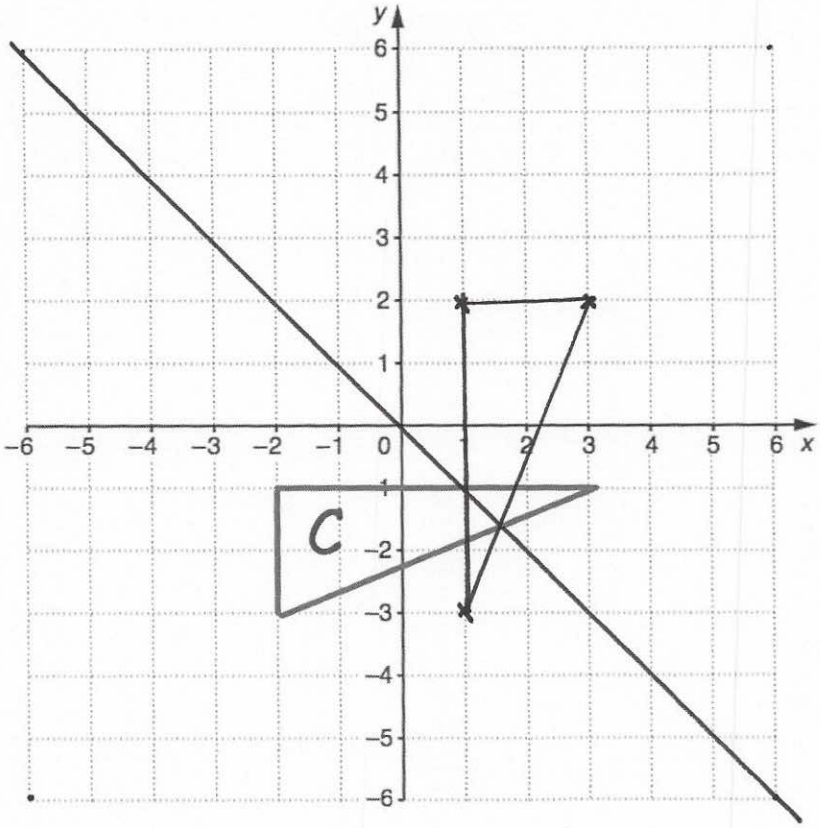

Reflect triangle C in the line $y = -x$

(2)

---

5. Jim is making green paint by mixing blue paint and yellow paint in the ratio 8:3

Jim has 120 litres of blue paint and 31.5 litres of yellow paint.

What is the maximum amount of green paint he can make?

$120 \div 8 = 15$

$31.5 \div 3 = 10.5$

If he uses all 31.5 litres of yellow, he will use $8 \times 10.5 = 84$ litres of blue

$84 + 31.5 =$

115.5 .....litres

(3)

© CORBETTMATHS 2018

6. y is inversely proportional to x

x	16	8	4
y	5	10	20

Complete the table above

$x \propto \frac{1}{y} \Rightarrow x = \frac{k}{y} \Rightarrow xy = k \quad 8 \times 10 = 8$

(2)

---

7. $(ax^b)^3 = 27x^{12}$ where *a* and *b* are positive integers.

Work out *a* and *b*

$(ax^b)^3 = a^3x^{3b}$

$\therefore a^3 = 27$

$3b = 12$

a = 3

b = 4

(2)

© CORBETTMATHS 2018

8. A group of friends have been surveyed.

38% have been to Canada.
80% have been to France.
11% have been to neither Canada or France.

Find the percentage of the group that have been to Canada and France.

100 − 11 = 89% have been to either or both

80 + 38 − 89 = 29% have been to both

29 %

(4)

---

9. The equation of a circle C, with centre O, is:

$x^2 + y^2 = 225$

(a) Find the coordinates of the centre O.

(0 , 0)

(1)

(b) Find the radius of C.

$\sqrt{225}$ = 15

(1)

© CORBETTMATHS 2018

10.

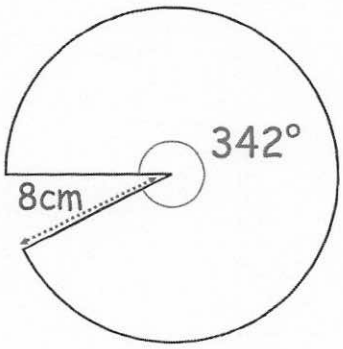

Find the area of the sector above.
Give your answer to 2 decimal places.

$$\text{area} = \frac{342}{360} \times \pi \times 8^2 = \frac{304}{5}\pi = 191.0088\ldots$$

191.01 .....cm²

(3)

11.

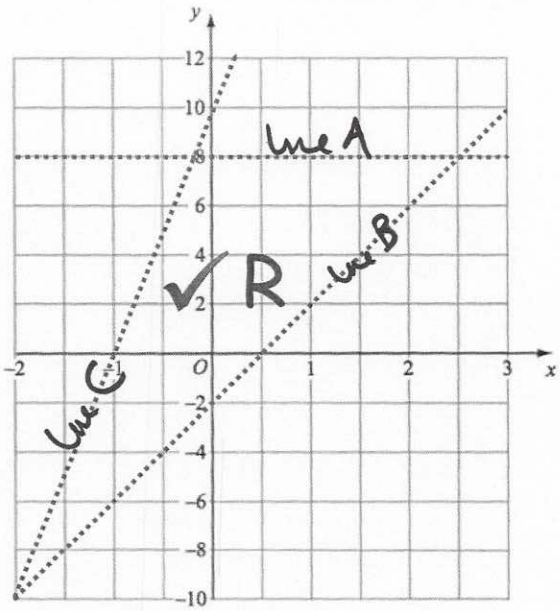

The region labelled R satisfies three inequalities.
State the three inequalities.

Line A : $y = 8$
Line B : $y = 4x - 2$
Line C : $y = 10x + 10$

$y < 8$
$y > 4x - 2$
$y < 10x + 10$

(3)

© CORBETTMATHS 2018

12.

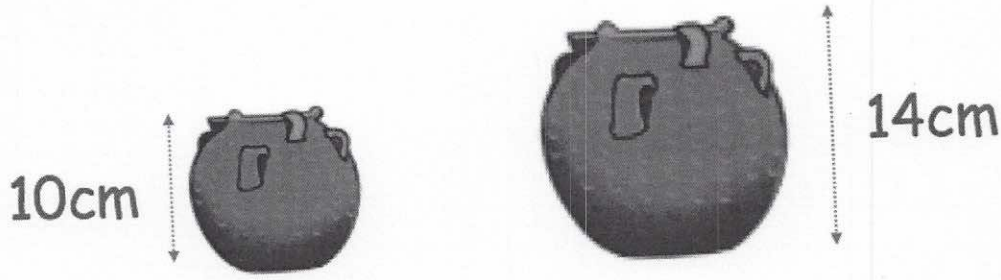

Mrs Hampton is potting plants.
She is using two mathematically similar pots, the smaller is 10cm tall and the larger 14cm tall.

She has three bags of soil, each containing 25 litres of soil.

With the first bag, Mrs Hampton fills 20 small pots using all of the soil in the bag.

How many large pots can be filled completely using the other two bags of soil?

height scale factor $= 14 \div 10 = 1.4$

volume scale factor $= 1.4^3 = 2.744$

small pot holds $\frac{25}{20} = 1.25$ litres

$\therefore$ large pot holds $1.25 \times 2.744 = 3.43$ litres

$\frac{50}{3.43} = 14.577\ldots$

14

(5)

© CORBETTMATHS 2018

13. Work out an expression for the nth term of this quadratic sequence

+6 +6

+11 +17 +23

3 14 31 54 ...

Give your answer in the form $an^2 + bn + c$

$\frac{6}{2} = 3$

$3n^2$: 3, 12, 27, 48

3 14 31 54

$2n - 2 \rightarrow$ 0 +2 +4 +6

$3n^2 + 2n - 2$

.....

(3)

14.

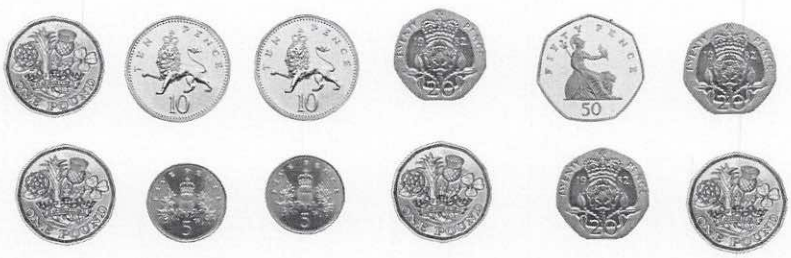

Jamie has some coins in his pocket.

Jamie has to pay 60p for a car park ticket.
He selects 3 coins at random, without replacement, from his pocket.

Work out the probability that he chooses the exact price of the ticket.

4 possible ways he can select exactly 60p

20p, 20p, 20p $= \frac{3}{12} \times \frac{2}{11} \times \frac{1}{10} = \frac{6}{1320}$

50p, 5p, 5p $= \frac{1}{12} \times \frac{2}{11} \times \frac{1}{10} = \frac{2}{1320}$ (this can happen in 3 ways)

so P(exactly 60p) $= \frac{6 + 3 \times 2}{1320} = \frac{12}{1320}$

.....

(5)

© CORBETTMATHS 2018

15.

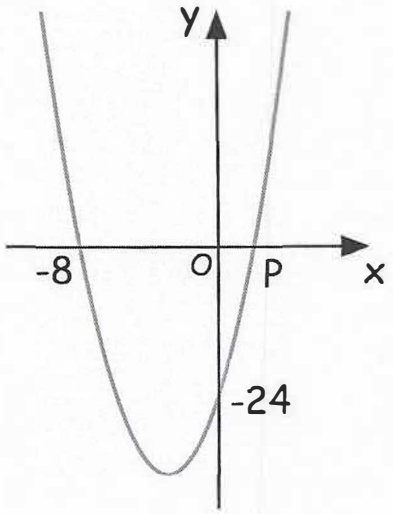

Below is a sketch of the graph $y = x^2 + bx + c$

The curve passes through the points $(-8,0)$, $(0, -24)$ and $(P, 0)$

Work out the coordinates of the turning point of the graph.

$c = -24$

$y = x^2 + bx - 24 = 0$

factorises to

$y = (x+3)(x-p) = 0$

$\therefore p = 3$

turning point happens half way between $x = -8$ & $x = 3$

$\therefore x = \frac{-8+3}{2} = -2.5$

$y = (x+2.5)^2 - 30.25$

(-2.5, -30.25)

(5)

© CORBETTMATHS 2018

16. (a) Show the equation $x^3 + 3x^2 + 5 = 0$ can be rearranged to give

$$x = -3 - \frac{5}{x^2}$$

$$x^3 = -3x^2 - 5$$

$$\div x^2 \quad x = -3 - \frac{5}{x^2}$$

(2)

(b) Using $x_{n+1} = -3 - \dfrac{5}{(x_n)^2}$

with $x_0 = -4$

find the values of x_1, x_2 and x_3

$$x_1 = -3 - \frac{5}{(-4)^2} = -3.3125$$

$$x_2 = \ldots$$

$x_1 =$ -3.3125

$x_2 =$ $-3.4556\ldots$

$x_3 =$ $-3.4187\ldots$

(3)

(c) Explain the relationship between the values of x_1, x_2 and x_3 and the equation $x^3 + 3x^2 + 5 = 0$

They are increasingly accurate approximations to a solution to the equation $x^3 + 3x^2 + 5 = 0$

(2)

© CORBETTMATHS 2018

17.

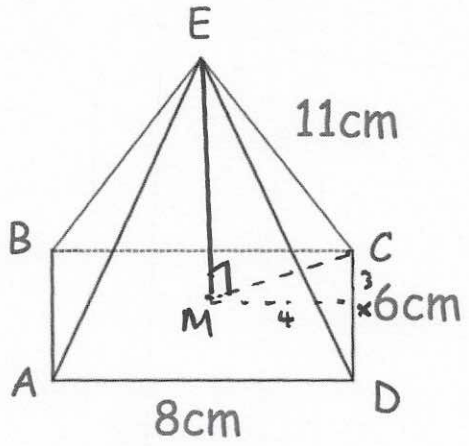

Shown below is a rectangular-based pyramid.
The apex E is directly over the centre of the base.

AD = 8cm
CD = 6cm
CE = 11cm

(a) Calculate the height of the pyramid

$h = EM$

$CM^2 = 3^2 + 4^2 \Rightarrow CM = 5$

$\therefore h^2 = 11^2 - 5^2 = \sqrt{96} = 4\sqrt{6}$

9.797.... cm

(3)

(b) Calculate the angle between face ABE and the based ABCD

this is the same as angle $E\hat{X}M$ is the diagram

$\tan E\hat{X}M = \frac{4\sqrt{6}}{4} \Rightarrow E\hat{X}M = \tan^{-1}(\sqrt{6}) =$ 67.8° °

(3)

© CORBETTMATHS 2018

18. Solve the equations

$$x^2 + y^2 = 25$$
$$x + y = 7$$

$x = 7 - y$

substitute to give

$(7 - y)^2 + y^2 = 25$

$49 - 14y + 2y^2 = 25$

$2y^2 - 14y + 24 = 0$

$y^2 - 7y + 12 = 0$

$(y - 3)(y - 4) = 0$

$y = 3, y = 4$

$\therefore x = 4 \quad x = 3$

$x = 3 \quad y = 3$

$y = 4 \quad x = 4$

(5)

© CORBETTMATHS 2018

19.

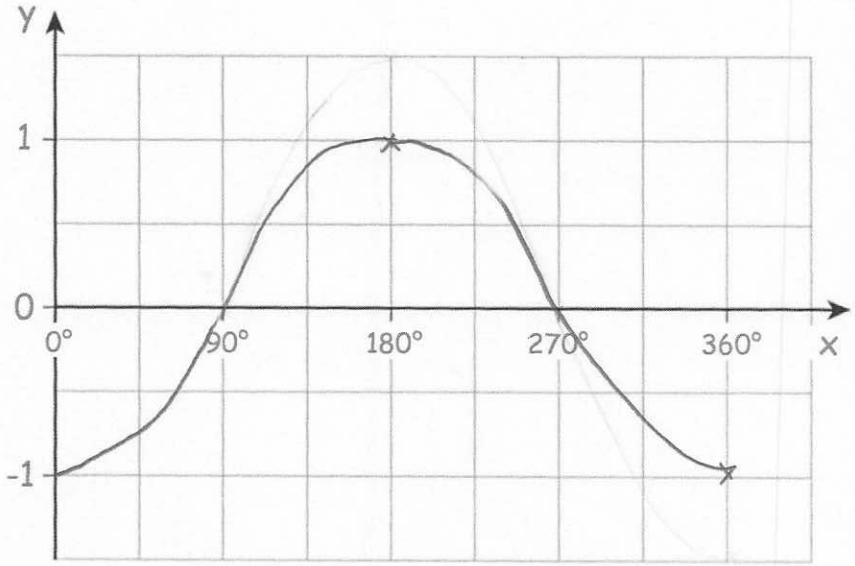

For all the values of x

$f(x) = x - 180$

$g(x) = cos\, x$

Draw the graph of the function $y = gf(x)$ for $0° \leq x \leq 360°$

(2)

$gf(x) = g(f(x))$

$= \cos(x - 180°)$

(which is $y = \cos x$ shifted 180° to the right

© CORBETTMATHS 2018

20.

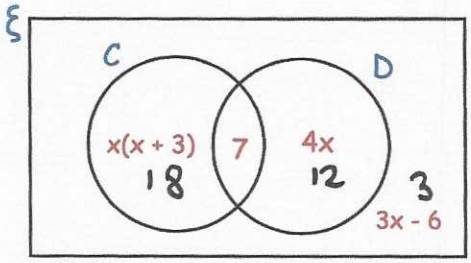

The Venn diagram shows information about the pets owned by 40 students

ξ = 40 students
C = students who own a cat
D = students who own a dog

A student is chosen at random.
They own a cat.
Work out the probability that they own a dog.

total = 40

$\therefore x^2 + 3x + 7 + 4x + 3x - 6 = 40$

$x^2 + 10x - 39 = 0$

$(x + 13)(x - 3) = 0$

$x = 3$ (ignore negative)

$P(\text{dog} | \text{cat}) = \frac{7}{25}$

.....

(5)

© CORBETTMATHS 2018

Q21.

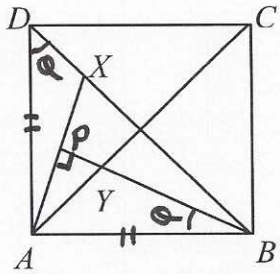

ABCD is a square, X is a point in the diagonal BD and the perpendicular from B to AX meets AC in Y.

Prove that triangles AXD and AYB are congruent.

AB = AD (since ABCD is a square)

$B\hat{A}Y = A\hat{D}X$ (= 45°) (since the diagonals bisect the right angles of the square)

If $Y\hat{B}A = \theta$

then

$B\hat{A}X = 90 - \theta$ (since in △ APB, the other 2 angles are 90° and θ)

$\therefore D\hat{A}X = \theta$

$\therefore Y\hat{B}A = D\hat{A}X = \theta$

∴ AXD & AYB are congruent ASA.

(5)

© CORBETTMATHS 2018