Name: Solutions

GCSE 9-1 Foundation Practice Paper Set B Paper 1 - Non Calculator

Corbettmaths

Equipment

1. A black ink ball-point pen.
2. A pencil.
3. An eraser.
4. A ruler.
5. A pair of compasses.
6. A protractor.

Guidance

1. Read each question carefully.
2. Don't spend too long on one question.
3. Attempt every question.
4. Check your answers seem right.
5. Always show your workings

Information

1. Time: 1 hour 30 minutes
2. The maximum mark for this paper is 80.
3. The marks for questions are shown in brackets
4. You may use tracing paper.

Question	Mark	Available
1		1
2		1
3		1
4		1
5		3
6		2
7		3
8		4
9		2
10		2
11		3
12		3
13		4
14		2
15		4
16		2
17		5
18		4
19		2
20		2
21		4
22		4
23		4
24		4
25		3
26		4
27		4
28		2
Total		80

© CORBETTMATHS 2019

1. Arrange in order from smallest to largest

0.240 0.300 0.125 0.200 0.199 0.18

0.125, 0.18, 0.199, 0.2, 0.24, 0.3

(1)

---

2. Write $\frac{4}{5}$ as a decimal

0.8

(1)

---

3. List all the factors of 20

1, 2, 4, 5, 10, 20

(1)

---

4. Round 8.4791 to 1 decimal place

8.5

(1)

© CORBETTMATHS 2019

5. (a) Work out $25 - 8 \times 2$

$25 - 16 =$

9

(1)

(b) Work out 3^3

$3 \times 3 \times 3 =$

27

(1)

(c) Work out $\sqrt{16}$

4

(1)

6.

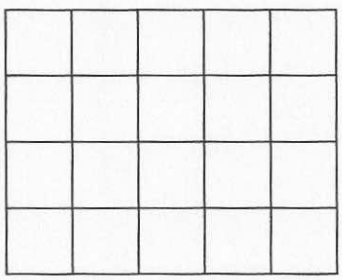

Jamie wants to shade $\frac{1}{3}$ of the grid.

Each square he decides to shade, he must shade in fully.

Can he successfully shade in $\frac{1}{3}$ of the grid?

Explain your answer.

No, as there are 20 squares, and 3 isn't a factor of 20

(2)

© CORBETTMATHS 2019

7.

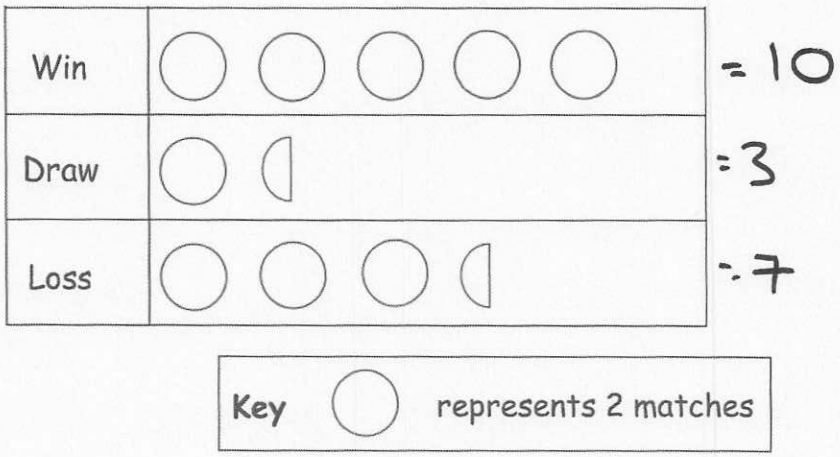

The pictogram below shows the results of Bath City over a season.

Each win is worth 3 points.
Each draw is worth 1 point.
Each lose is worth 0 points.

How many points did Bath City earn over the season?

$10 \times 3 + 3 =$

33 .....points
(3)

© CORBETTMATHS 2019

8.

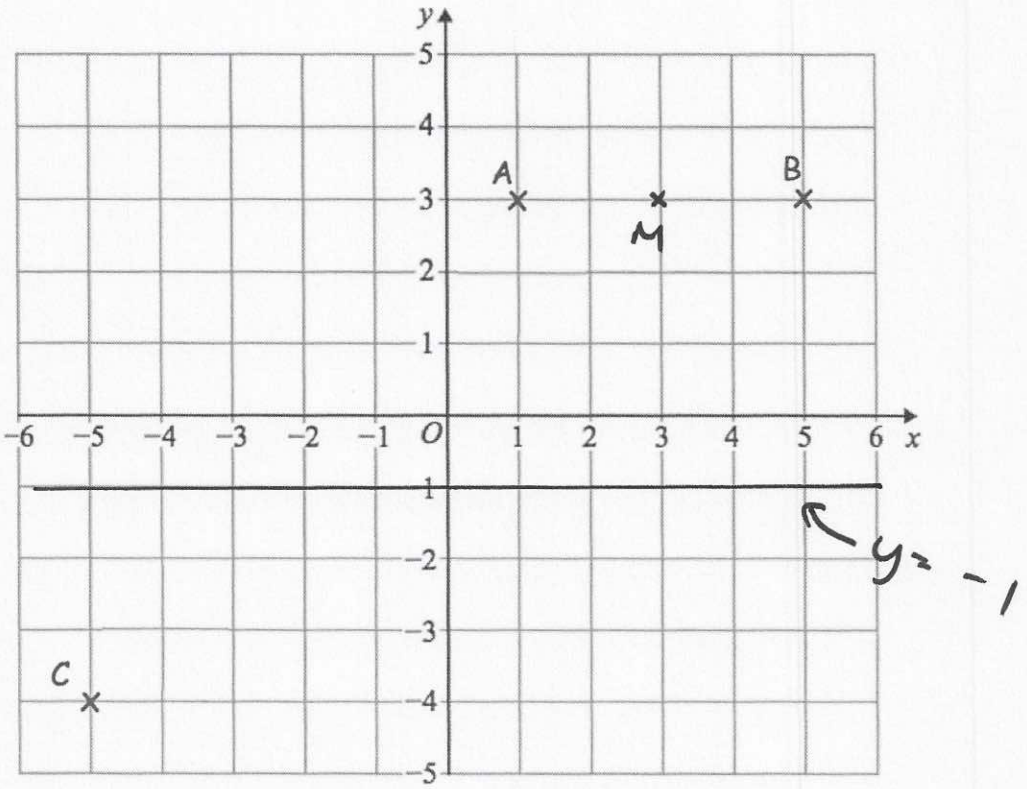

(a) Write down the coordinates of A.

(1 , 3)

(1)

(b) Write down the coordinates of C.

(−5 , −4)

(1)

M is the midpoint of the line from A to B.

(c) Write down the coordinates of M.

(3 , 3)

(1)

(d) Draw the graph of $y = -1$ on the grid.

(1)

© CORBETTMATHS 2019

9. $w = 8$
$x = 5$

Work out the value of $7w - 9x$

$7 \times 8 - 9 \times 5$

$= 56 - 45 =$

11

(2)

---

10. Two different **prime numbers** have a sum of 38

7	+	31	= 38
prime number		prime number	

Write the two numbers in the boxes above

(2)

© CORBETTMATHS 2019

11. (a) Circle the two fractions that are **not** equivalent to $\frac{2}{3}$

$\frac{14}{21}$ $\frac{20}{33}$ $\frac{15}{25}$ $\frac{12}{18}$

(1)

(b) Work out $\frac{8}{9} - \frac{1}{3}$

$8/9 - 3/9 =$

$5/9$

(2)

© CORBETTMATHS 2019

12.

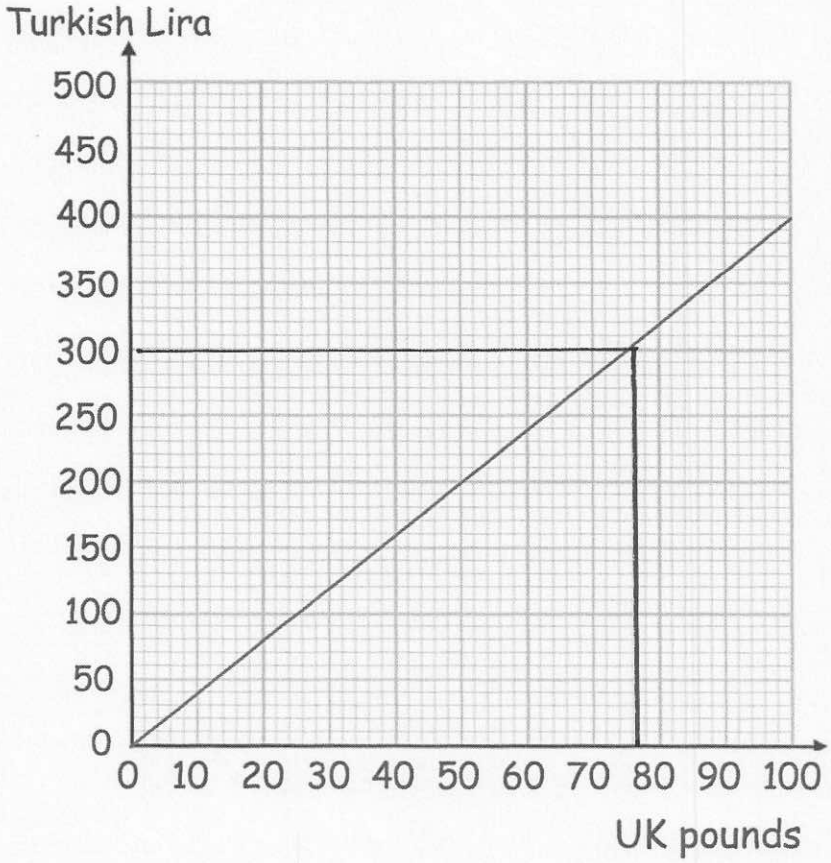

Richard has 300 Turkish Lira and £800.

He buys a flight that cost 900 Turkish Lira.
He pays with the 300 Turkish Lira and some of his pounds.

Work out how many pounds he has left.

900 - 300 = 600 Turkish Lira left to to pay

300 T.L. = £75

600 T.L. = £150

800 - 150 =

£ 650

(3)

© CORBETTMATHS 2019

13. Felicity has two boxes of counters, each with an equal ratio of black and white beads.

In box A, 54 of the beads of black and 36 are white.
There are 162 white beads in box B.

Work out how many beads are there in the two boxes in total.

	A	×4½	B
Black	54		243
white	36	×4½	162

total = 54 + 36 + 243 + 162

=

495

(4)

14.

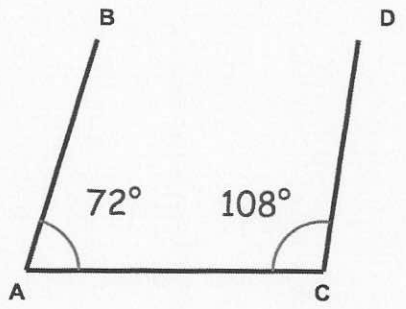

Not drawn accurately

Edward says the lines AB and CD are parallel.
Is Edward correct?
Explain your answer.

Yes, since 72° + 108° = 180°

(2)

© CORBETTMATHS 2019

15. Charlotte and Melissa booked theatre tickets costing £180.
They have a voucher that entitles them to 20% off the total price.
Charlotte and Melissa share the total cost of the tickets in the ratio 5:7.

Work out how much more Melissa pays than Charlotte.

20% of 180 = £36

∴ they pay 180 - 36 = £144

144 ÷ 12 = 12

C: 5 × 12 = 60

M: 7 × 12 = 84

84 - 60

£ 24

(4)

16.

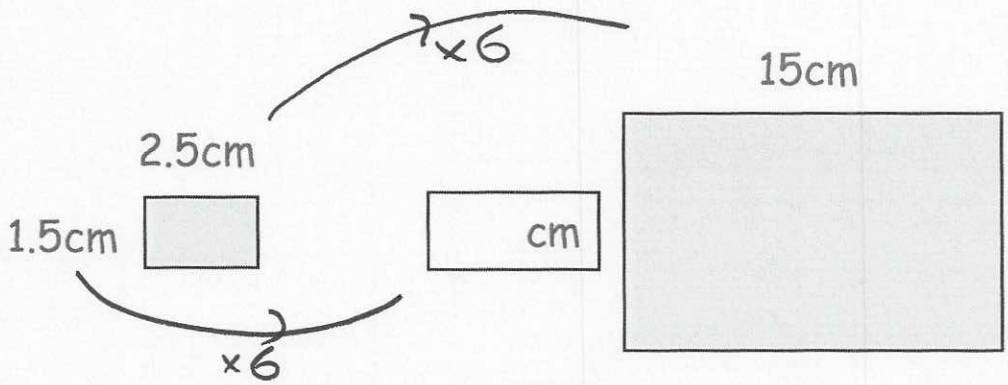

Here are two similar rectangles.

Work out the missing length

15 ÷ 2.5 = 6

1.5 × 6 =

9 cm

(2)

© CORBETTMATHS 2019

17. During a weekend 60 buses arrive in a village.

43 of the 50 buses that arrive on a Saturday are on time.
2 of the buses that are on a Sunday are late.

(a)

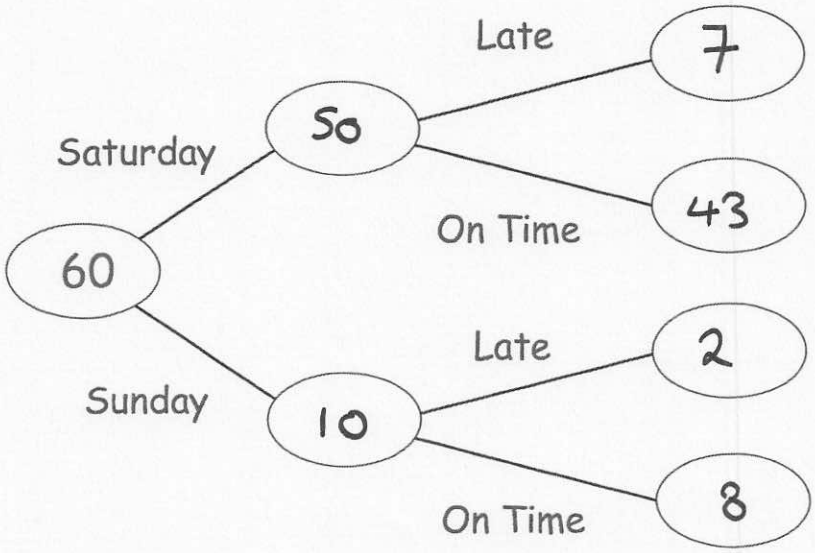

Show this information on the frequency tree.

(3)

Tiernan says "it is more likely a bus will be late on Saturday than on a Sunday."

Explain why Tiernan is wrong.

P(late on Saturday) = $\frac{7}{50}$

P(late on Sunday) = $\frac{2}{10}$ = $\frac{10}{50}$

∴ probability of being late on Sunday is higher

(2)

© CORBETTMATHS 2019

18. Flower pots normally cost £4 each.

Two shops have special offers.

Gardenbase	Lawn Factory
20% off	Buy 5 get 2 free

Laura wants to buy 30 flower pots.

Which shop should Laura buy them from?
You must show your working.

Gardenbase:

4 x 30 = £120 20% = £24

120 - 24 = £96

LawnFactory

7 cost 5 x 4 = £20

28 cost 20 x 4 = £80

+2 more = £88

Lawn factory is cheaper

(4)

© CORBETTMATHS 2019

19.

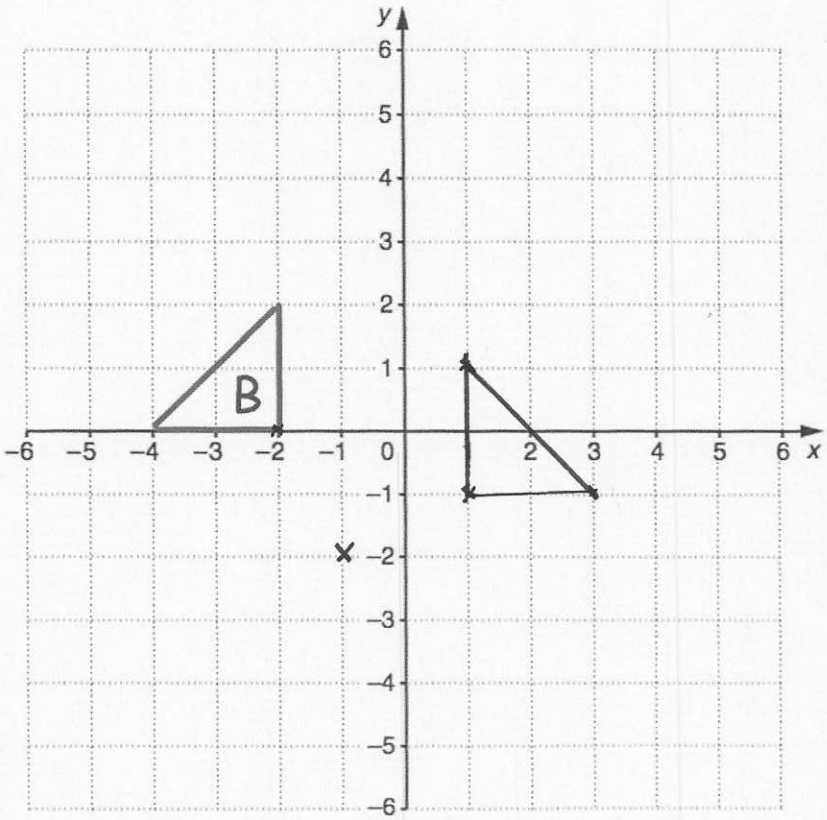

Rotate shape **B** 90° clockwise about (–1, –2)

(2)

---

20. Work out the value of

$$\frac{2^{-4} \times 2^{-3}}{2^{-11}} = \frac{2^{-7}}{2^{-11}}$$

$$= 2^{4} =$$

16

.....

(2)

© CORBETTMATHS 2019

21. $s = vt - \frac{1}{2}at^2$

$s = 20 \quad t = 4 \quad a = -3$

(a) Work out the value of v

$20 = 4v - \frac{1}{2} \times -3 \times 4^2$

$20 = 4v + 24$

$4v = -4$

$v = -1$

(2)

(b) Make a the subject of $s = vt - \frac{1}{2}at^2$

$vt = s + \frac{1}{2}at^2$

$\frac{1}{2}at^2 = vt - s$

$at^2 = 2vt - 2s$

$a = \frac{2vt - 2s}{t^2}$

(2)

© CORBETTMATHS 2019

22. Edward and his four friends go on holiday.
The total cost of the holiday is £3600.

Edward is going to stay longer than his friends and he is going to pay 35% of the total cost.

The rest of the total cost is to be shared equally between his four friends.

Edward says,

"*I pay twice as much money for the holiday than each of my friends.*"

Is Edward correct?
Explain your answer.

35% of 3600 = 360 + 360 + 360 + 180

= £1260

3600 - 1260 = £2340

2340 ÷ 4 = £585

which is not half of £1260,

so he is incorrect

(4)

© CORBETTMATHS 2019

23. It would take 48 days for 5 men to build a house.

(a) How much longer would it take if only 4 men built the house?

×5 { 48 days - 5 men
240 days - 1 man
÷4 { 60 days - 4 men

60

(3)

(b) State one assumption you made in working out your answer to (a)

That all the men work at the same rate

(1)

---

24. Helen jogs at an average speed of 9.8 kilometres per hour.

Helen runs 3 kilometres.

(a) Work out an estimate for how long it takes Helen to run 3 kilometres.

$t = \frac{d}{s} = \frac{3}{10}$ hours $\simeq$ 18 mins

18 mins

(3)

(b) Is your answer to (a) an underestimate or an overestimate?
Give a reason for your answer.

under, as I rounded up the speed, so in reality she won't be running as fast

(1)

© CORBETTMATHS 2019

25. Solve the simultaneous equations

$3x + 5y = 1$
$2x - 3y = 7$

Do not use trial and improvement

$9x + 15y = 3$
$10x - 15y = 35$ +

$19x = 38$
$x = 2$

$6 + 5y = 1$
$5y = -5$
$y = -1$

x = 2 y = -1

(3)

© CORBETTMATHS 2019

26.

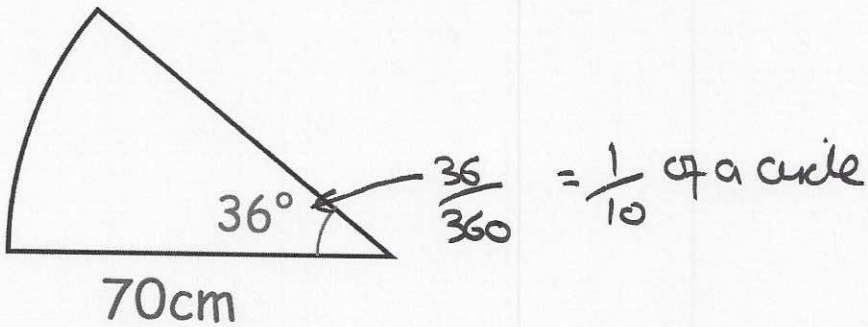

For each sector below, calculate the perimeter of this sector.
Leave your answer in terms of π

circumference $= \pi \times d = 140\pi$

arc $= \frac{1}{10}$ of $140\pi = 14\pi$

$\therefore$ perimeter $= 14\pi + 70 + 70 =$

$14\pi + 140$ .....cm

(4)

© CORBETTMATHS 2019

27. Natalie has 8 socks in a drawer.

5 of the socks are black.
3 of the socks are white.

Natalie takes out a sock at random, writes down its colour and puts it back into the drawer.
Then Natalie takes out a second sock, at random, and writes down its colour.

(a)

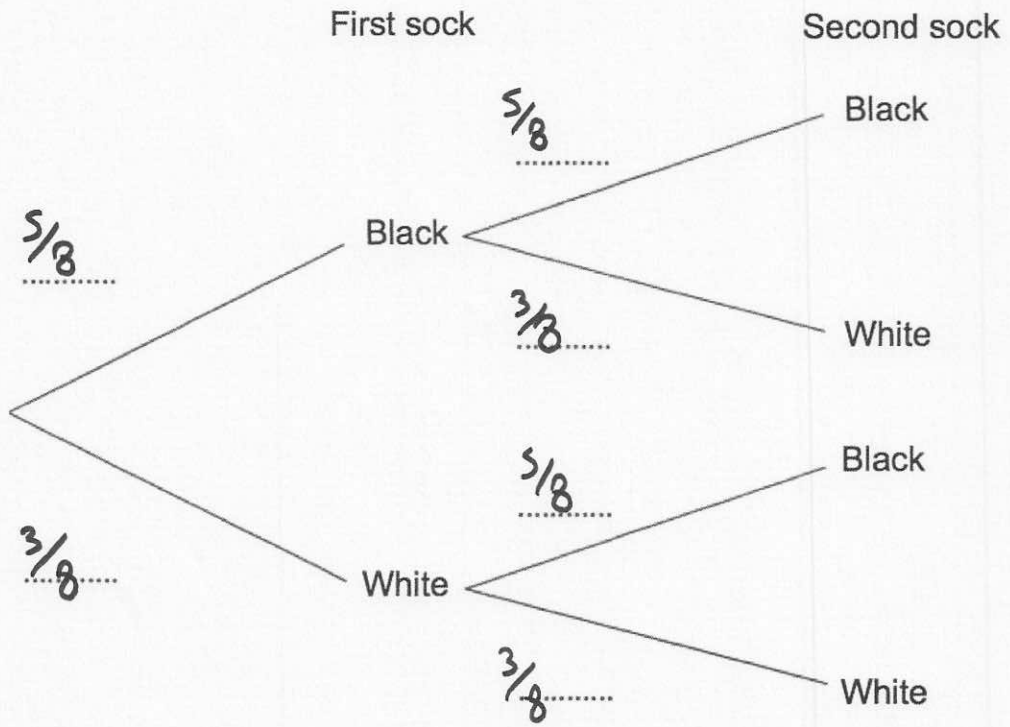

Complete the probability tree diagram.

(2)

(b) Work out the probability that the two socks are the same colour.

Black - black = $5/8 \times 5/8 = 25/64$

white - white = $3/8 \times 3/8 = 9/64$

$34/64$

$34/64$

(2)

© CORBETTMATHS 2019

28.

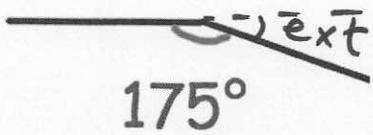

Shown below is one interior angle from regular polygons.

Calculate how many sides the polygons have.

exterior angle = 180 - 175 = 5°

360 ÷ 5 = 72

72

(2)

© CORBETTMATHS 2019