AQA

2023 PRACTICE PAPER SET 1

Please write clearly, in block capitals.

Centre number | | | | | | Candidate number | | | | |

Surname _____

Forename(s) _____

Candidate signature _____

GCSE MATHEMATICS

H

Higher Tier Paper 3 Calculator

Time allowed: 1 hour 30 minutes

Materials

For this paper you must have:
- mathematical instruments
- a calculator.

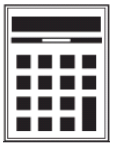

Instructions
- Use black ink or black ball-point pen. Draw diagrams in pencil.
- Answer **all** questions.
- You must answer the questions in the spaces provided. Do not write outside the box around each page or on blank pages.
- Do all rough work in this book. Cross through any work you do not want to be marked.

Information
- The marks for questions are shown in brackets.
- The maximum mark for this paper is 80.
- You may ask for more answer paper, graph paper and tracing paper. These must be tagged securely to this answer book.

Advice
- In all calculations, show clearly how you work out your answer.

For Examiner's Use	
Pages	Mark
2 - 3	
4 - 5	
6 - 7	
8 - 9	
10 - 11	
12 - 13	
14 - 15	
16 - 17	
18 - 19	
20	
TOTAL	

Do not write outside the box

1 The ratio of $x : y$ is 3 : 4

What fraction of y is x?

[1 mark]

Answer _____

2 The probability that a biased coin lands on heads is $\frac{2}{5}$

The coin is spun twice.

Work out the probability of two heads.

[2 marks]

_____

_____

_____

Answer _____

3 Work out the next term of this quadratic sequence.

[2 marks]

5 6 9 14 _____

_____

_____

_____

_____

_____

_____

Answer _____

Do not write outside the box

4

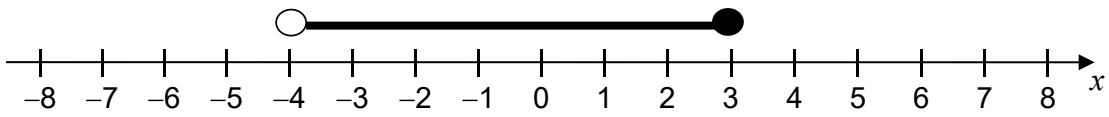

Circle the inequality shown by the diagram.

[1 mark]

$-4 < x < 3$ $\quad$ $-4 \leqslant x < 3$ $\quad$ $-4 < x \leqslant 3$ $\quad$ $-4 \leqslant x \leqslant 3$

5 Factorise fully $10a^2 + 25a$

[2 marks]

Answer _____

6 In a school, 60% of the students are senior.

45% of the seniors have school meals.

75% of the juniors have school meals.

What percentage of the students (seniors and juniors) have school meals?

[3 marks]

Answer _____ %

11

Turn over

Do not write outside the box

7

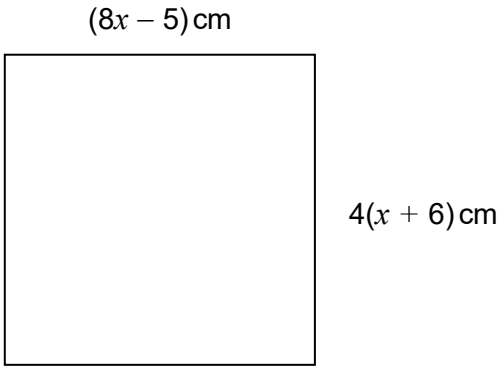

The diagram shows a square.

Work out the length of one side of the square.

[4 marks]

Answer _____ cm

Do not write outside the box

8

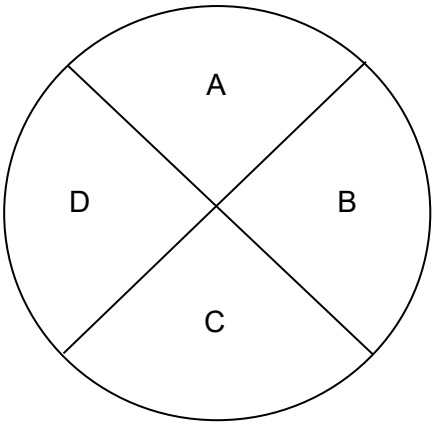

Here is a fair 4 section spinner.

8 (a) Steven is going to spin the spinner eight times.

He says,

"I will get two of each letter."

Give a reason why he could be wrong.

[1 mark]

8 (b) Charlotte spins the spinner 50 times.
Her results are shown below.

Letter	A	B	C	D
Frequency	20	13	10	7

Work out the relative frequency of not spinning a vowel.

[2 marks]

Answer _____

7

Turn over

Do not write outside the box

9

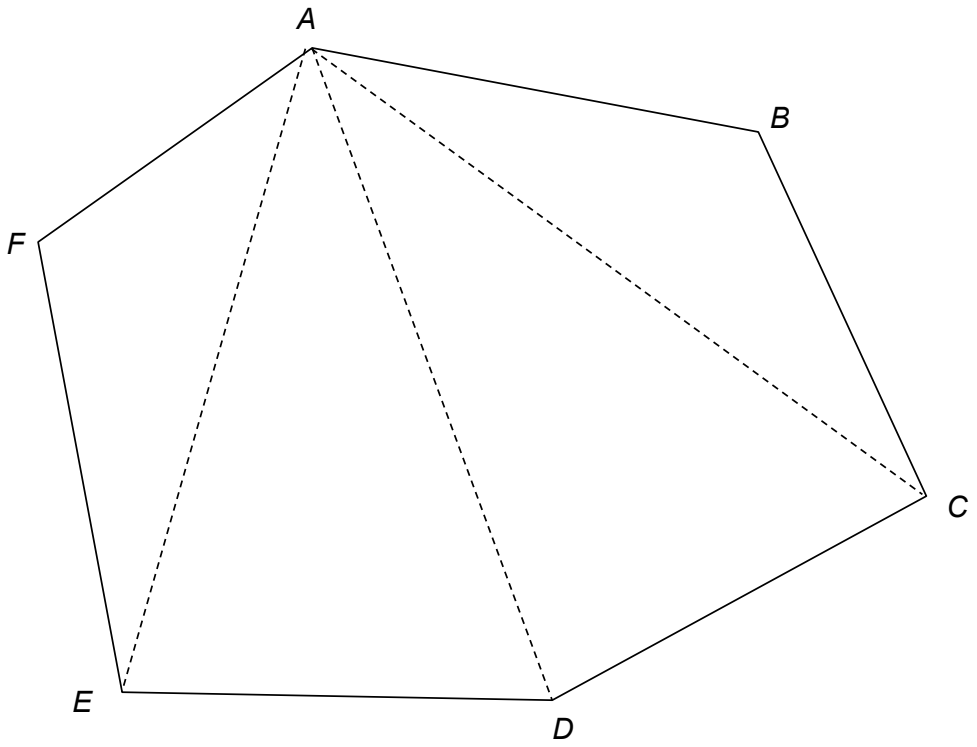

Polygon *ABCDEF* is divided into triangles as shown.

Use the triangles to work out the sum of the interior angles of polygon *ABCDEF*.

You **must** show your working.

[2 marks]

Answer _____ °

Do not write outside the box

10

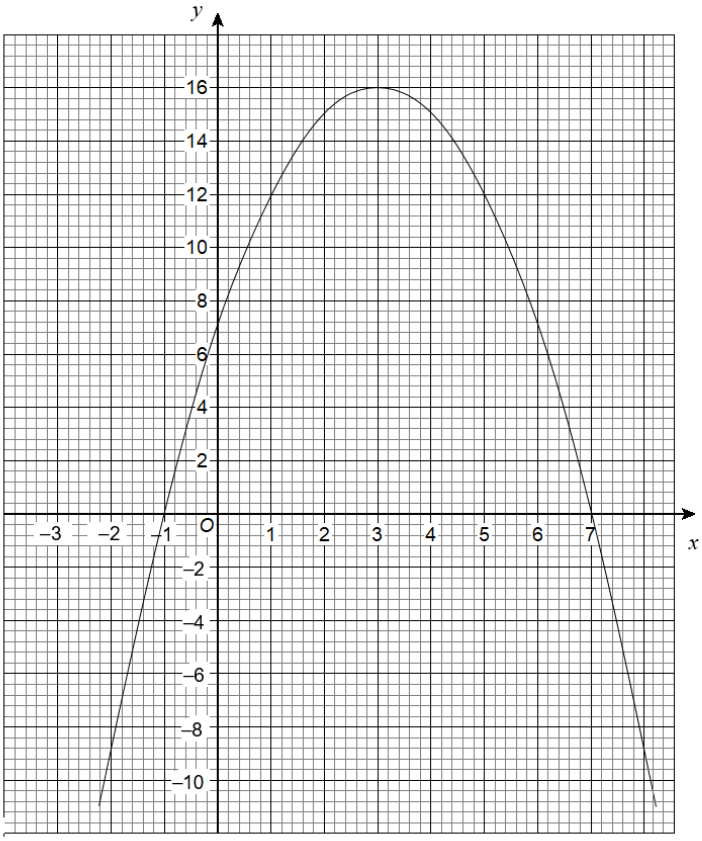

The graph $y = a + bx - x^2$ is shown.

10 (a) Write down the coordinates of the turning point of the curve.

[1 mark]

Answer (_____ , _____)

10 (b) Write down the value of a

[1 mark]

$a =$ _____

10 (c) Circle the two roots of $a + bx - x^2 = 0$

[1 mark]

–1 and 7 1 and –7 1 and 7 –1 and –7

5

Turn over

Do not write outside the box

11 Fatimah and four other women threw javelins in a competition.

The distances, in metres, of the four other women are shown.

15.2 15.9 16.1 16.8

The mean distance for **all** five women was 16.04 metres.

Did Fatimah throw the javelin the furthest?

You **must** show your working.

[3 marks]

Yes ☐ No ☐

12 A circle has equation $x^2 + y^2 = 25$

Work out the length of its radius.

[1 mark]

Answer _____

Do not write outside the box

13 (a) Simplify fully $(2x^4y^{-3})^4$

[2 marks]

Answer _____

13 (b) Expand and simplify $(3x + 6y)(2x - 7y)$

[3 marks]

Answer _____

14 b and c are **different** prime numbers between 15 and 30. a is an integer.

$$a = \sqrt{4b + c}$$

Work out a possible set of values for a, b and c

[3 marks]

$a =$ _____ $b =$ _____ $c =$ _____

12

Turn over

Do not write outside the box

15 An amount of money was invested for 5 years.

It earned **compound** interest at 3.5% per year.

After 5 years the total value of the investment was £11876.86

15 (a) Toni is trying to work out the total interest earned.

Toni

Interest for 5 years $= £11876.86 \times 1.35 \times 5$

State what is wrong with Toni's method.

[1 mark]

15 (b) Work out the total interest earned.

[3 marks]

Answer £ _____

Do not write outside the box

16

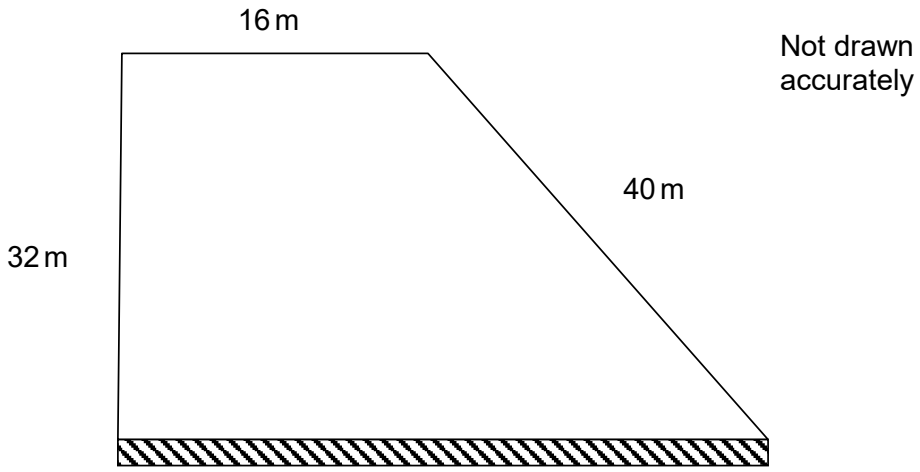

The diagram shows a lawn with a patio along one edge.

1 kg of grass seed covers 2.5 m^2 of lawn.

Each 1 kg of grass seed costs £1.20

Work out the total cost of grass seed needed to cover the lawn.

[5 marks]

Answer £ _____

9

Turn over

Do not write outside the box

17 In the USA in 2020

25% of the population were over 76 years old
50% of the population were under 40 years old
the inter-quartile range of the ages was 51 years
the oldest person was 98 years old.

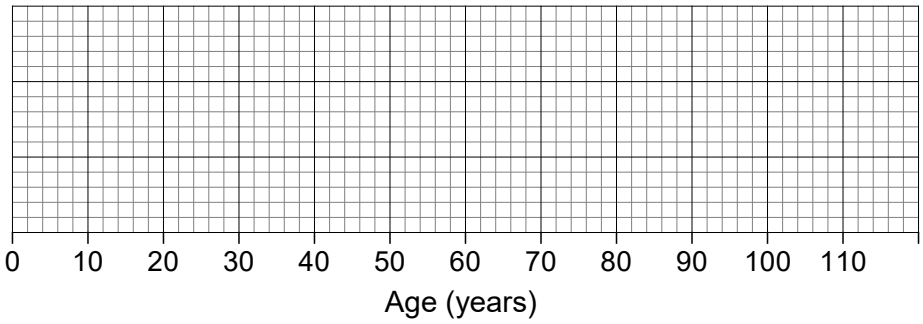

17 (a) Show the information on a box plot.

[3 marks]

17 (b) It is predicted that in 2050 the age distribution in the USA will have:

lower quartile	30 years
median	45 years
upper quartile	70 years

Make two comments about the predicted change in the age distribution in the USA from 2020 to 2050

[2 marks]

Comment 1 _____

_____

_____

Comment 2 _____

_____

_____

Do not write outside the box

18

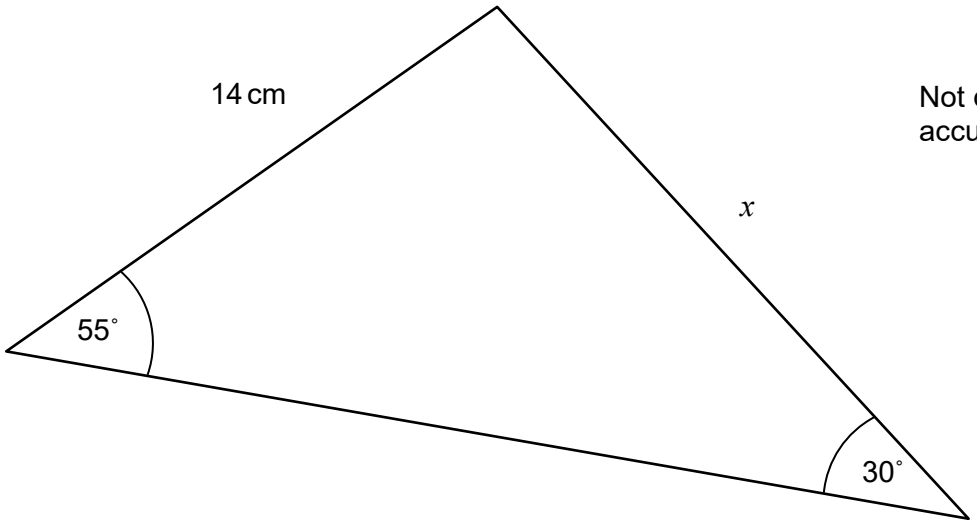

Work out the value of x

[2 marks]

Answer _____ cm

Turn over for the next question

7

Do not write outside the box

19 The ratio of the number of adult to junior members at a gym is 7 : 6

Fourteen more juniors join the gym.

The ratio of the number of adults to juniors at the gym is now 7 : 8

Work out the total number of people at the gym.

[3 marks]

Answer _____

20 $3x^2 - 18x + c \equiv a(x - b)^2 - 4b$

Work out the value of c

[3 marks]

$c =$ _____

Do not write outside the box

21 Mersenne primes are prime numbers that can be written in the form

$2^n - 1$ where n is a whole number.

21 (a) Prove that $2^{10} - 1$ is not a Mersenne prime.

[2 marks]

21 (b) There are Mersenne primes when $n = 2$ and when $n = 3$

Joseph says,

"The ratio of the indices is 2 : 3

This means the ratio of the Mersenne primes is 2 : 3"

Show that Joseph is wrong.

[1 mark]

9

Turn over

Do not write outside the box

22 For all values of x, $f(x) = 2x^2 + 3$ $g(x) = x + 4$

22 (a) Show that $fg(x) = 2x^2 + 16x + 35$

[2 marks]

22 (b) Solve $fg(x) = gf(x)$

[4 marks]

$x =$ _____

Do not write outside the box

23 A formula connecting density (d), mass (m) and volume (v) is

$$d = m / v$$

$d = 200$ g/m^3 to 2 significant figures

$v = 7.15$ m^3 to 3 significant figures

Work out the upper and lower bounds for m

Give your answers to the nearest integer.

[4 marks]

Upper bound _____

Lower bound _____

Turn over for the next question

10

Do not write outside the box

24

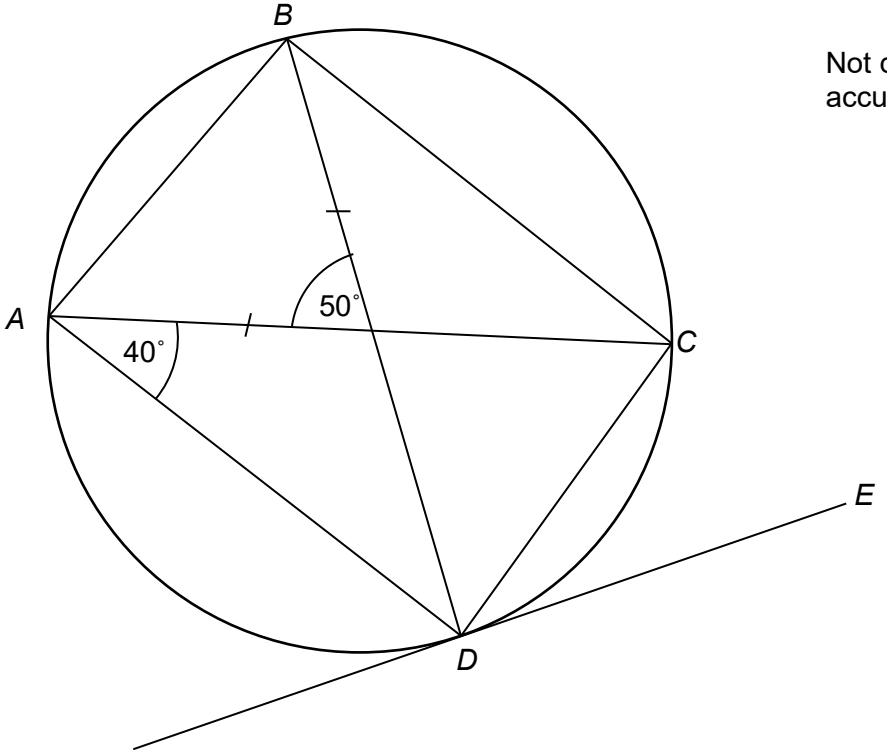

A, *B*, *C* and *D* are points on a circle.

Not drawn accurately

Tick whether each statement is true or false.

Give a reason for your answer.

[4 marks]

Statement	**True**	**False**
AC is a diameter	☐	☐

Reason _____

_____

_____

Do not write outside the box

Statement	True	False
Angle $ADC = 75^\circ$	☐	☐

Reason _____

_____

_____

Statement	True	False
Angle $CDE = 40^\circ$	☐	☐

Reason _____

_____

_____

Turn over for the next question

4

25

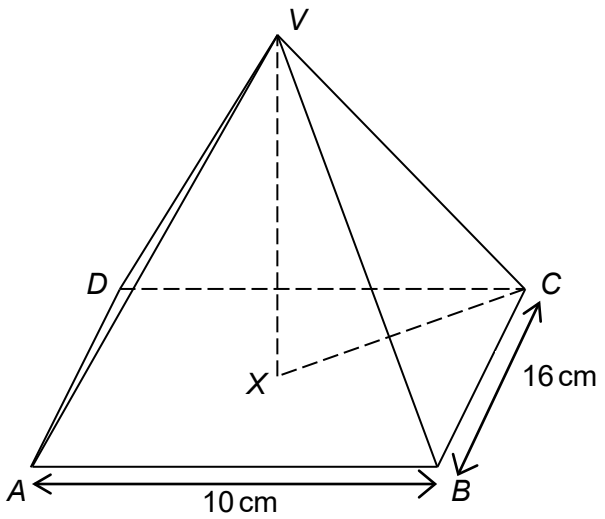

Volume of a pyramid $= \frac{1}{3} \times$ area of base $\times$ perpendicular height

VABCD is a rectangular-based pyramid with volume 640 cm^3

X is the centre of the horizontal base, directly below *V*.

Work out the angle between *VC* and the base.

[6 marks]

Answer _____ °

END OF QUESTIONS

Copyright information

For confidentiality purposes, all acknowledgements of third-party copyright material are published in a separate booklet. This booklet is published after each live examination series and is available for free download from www.aqa.org.uk.

Permission to reproduce all copyright material has been applied for. In some cases, efforts to contact copyright-holders may have been unsuccessful and AQA will be happy to rectify any omissions of acknowledgements. If you have any queries please contact the Copyright Team.

Copyright © 2022 AQA and its licensors. All rights reserved.

6